Name _____ Date _____

Practice
Lesson 1

Measuring Length with Nonstandard Units

About how long is each line?
Use paper clips to measure.

1. A

about _____ paper clips

2. B

about _____ paper clips

3. C

about _____ paper clips

4. D

about _____ paper clips

5. E

about _____ paper clips

6. Which line is the longest?

_____

© Education Development Center, Inc.

Name _____ Date _____

Practice
Lesson 2

Comparing and Ordering Lengths

1.

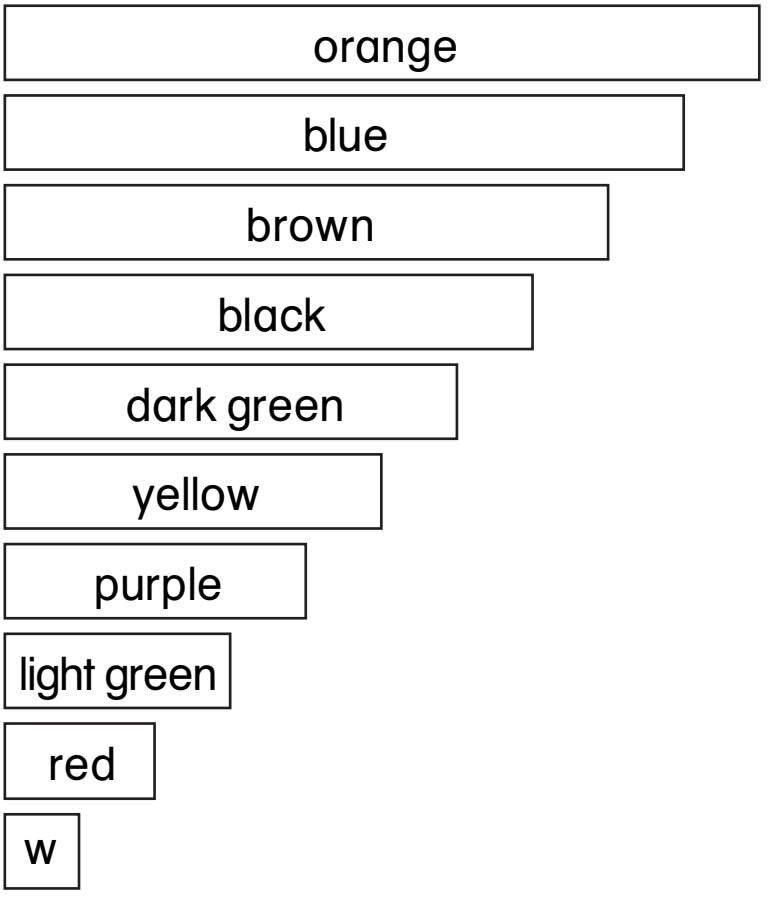

Color the rods.

Write >, <, or =.

2. red < blue	**3.** yellow ◯ black
4. red ◯ white	**5.** blue ◯ dark green
6. purple ◯ yellow	**7.** black ◯ brown

8. red + purple ◯ red + yellow

9. blue + black ◯ brown + blue

© Education Development Center, Inc.

Name _____ Date _____

Practice
Lesson 3

Measuring with a Centimeter Ruler

Use a centimeter ruler. Draw each line.

1. 7 centimeters long

2. 10 centimeters long

3. a little more than 14 centimeters long

4. a little less than 5 centimeters long

5. Draw a square. Make each side 3 centimeters long.

© Education Development Center, Inc.

Name _____ Date _____

Practice
Lesson 4

Measuring with an Inch Ruler

Draw the lines.

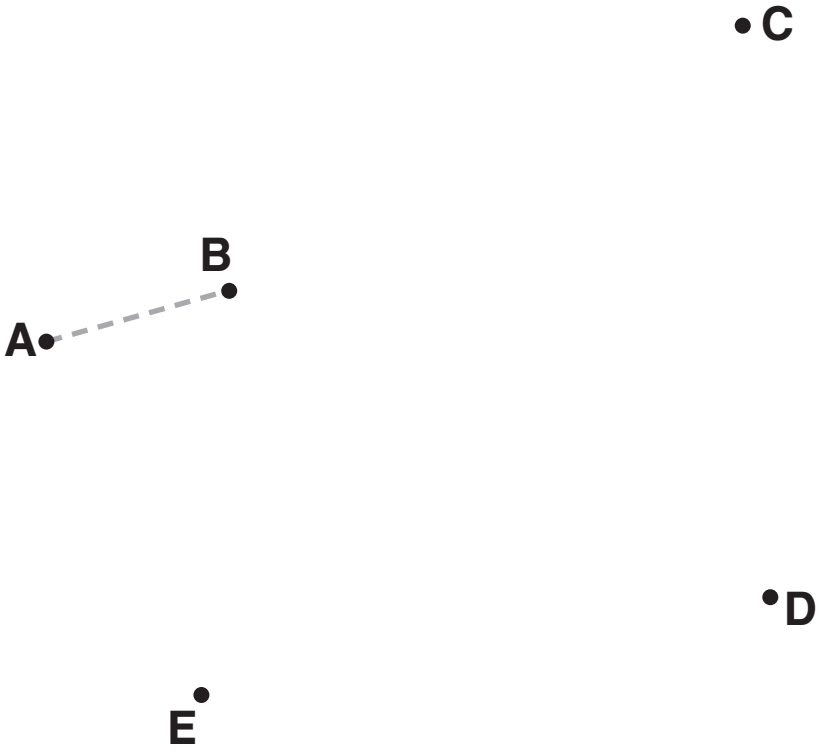

Measure to the nearest inch.

Line	Length
A to **B**	about _____ inch
B to **C**	about _____ inches
C to **D**	about _____ inches
D to **E**	about _____ inches
E to **A**	about _____ inches

© Education Development Center, Inc.

Name _____ Date _____

Practice
Lesson 5

Comparing Figures by Size

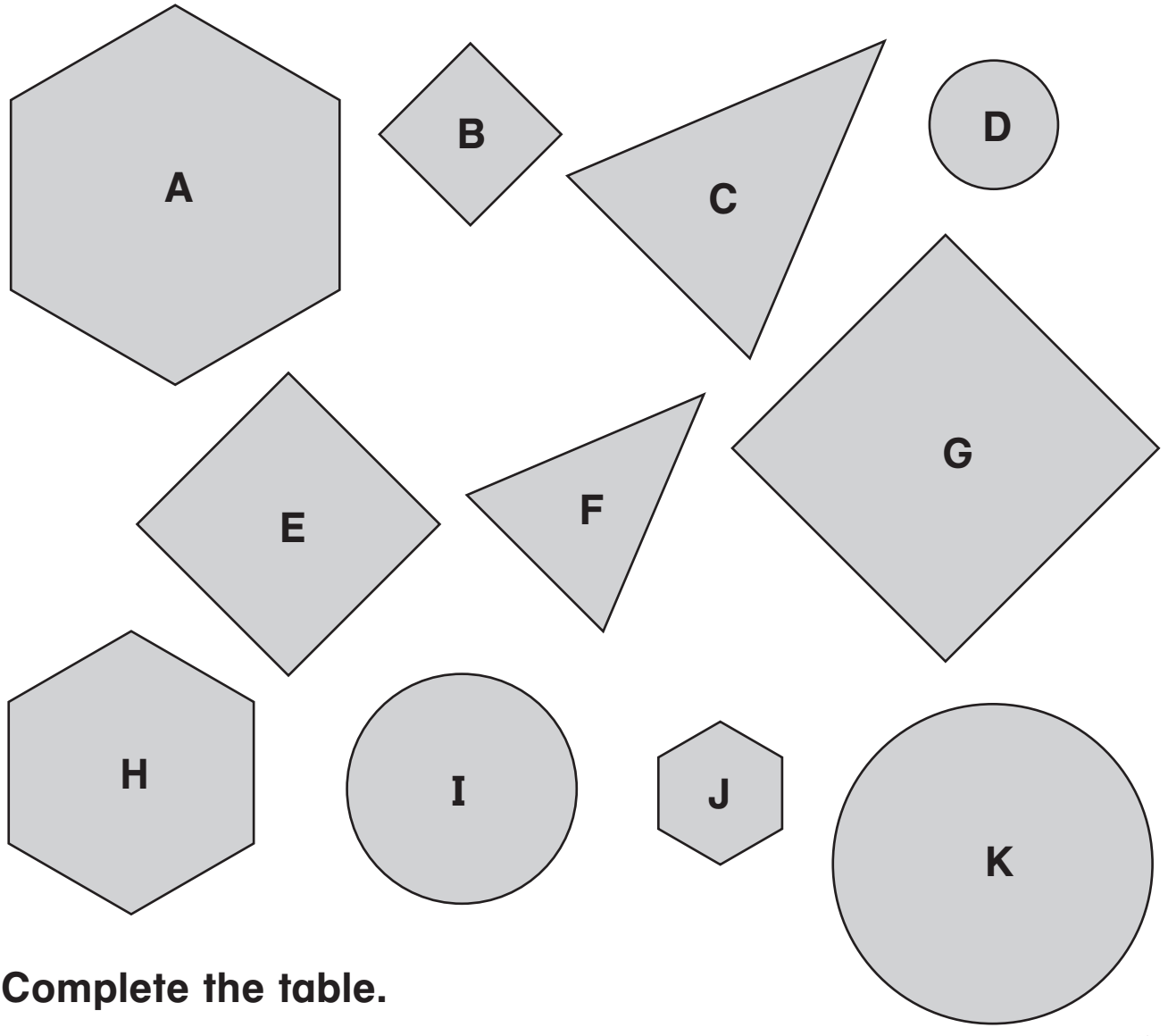

Complete the table.

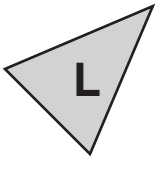

	Largest	In-Between	Smallest
Square □	G		
Circle ○		I	
Triangle △			
Hexagon ⬡			

© Education Development Center, Inc.

Name _____ Date _____

Practice
Lesson 6

Exploring Area

Connect the dots. Measure to the nearest inch.

1.

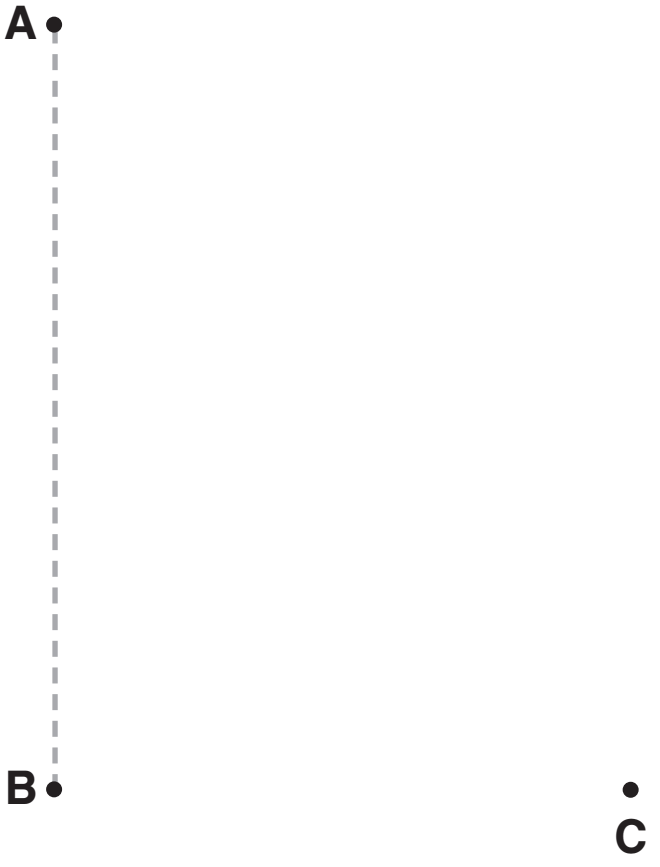

Line	Length
A to **B**	about 4 inches
B to **C**	about _____ inches
C to **A**	about _____ inches

2.

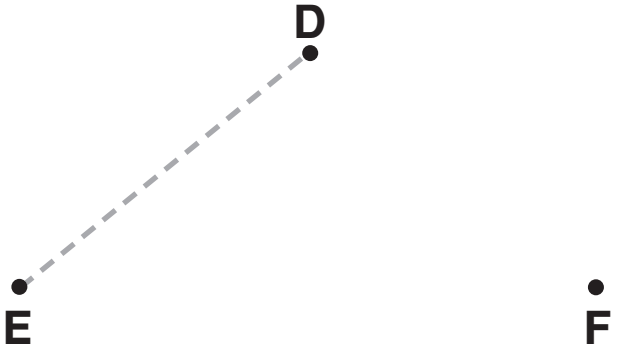

Line	Length
D to **E**	about _____ inches
E to **F**	about _____ inches
D to **F**	about _____ inches

3. Which triangle covers more area?

_____

© Education Development Center, Inc.

Name _____ Date _____

Practice
Lesson 7

Finding Area on a Grid

What is the area of each shaded figure?

1.

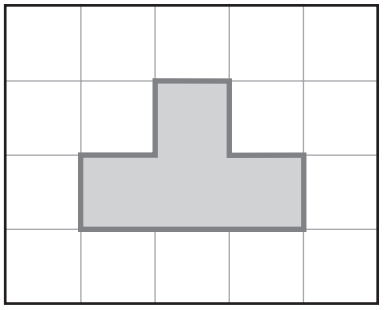

4

2.

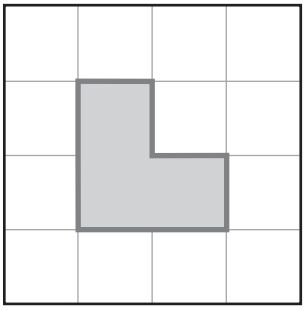

3.

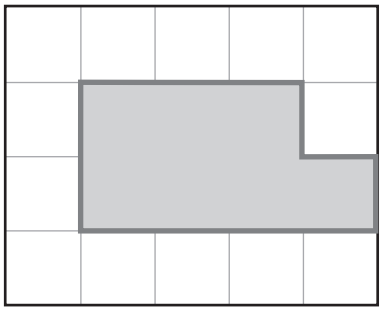

4.

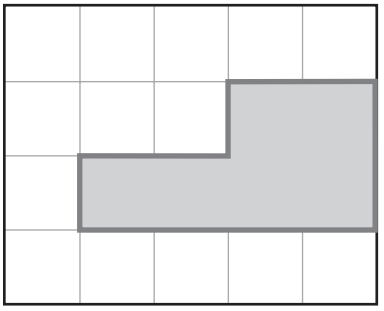

5.

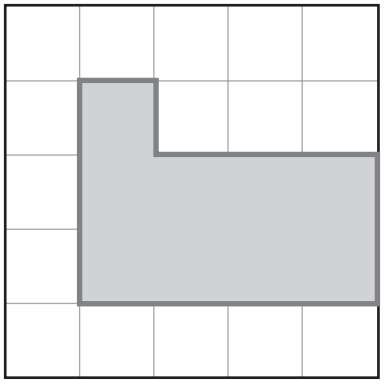

6.

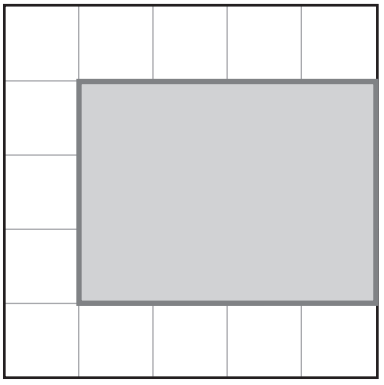

© Education Development Center, Inc.

Name _____ Date _____

Practice
Lesson 8

Comparing Areas

1.

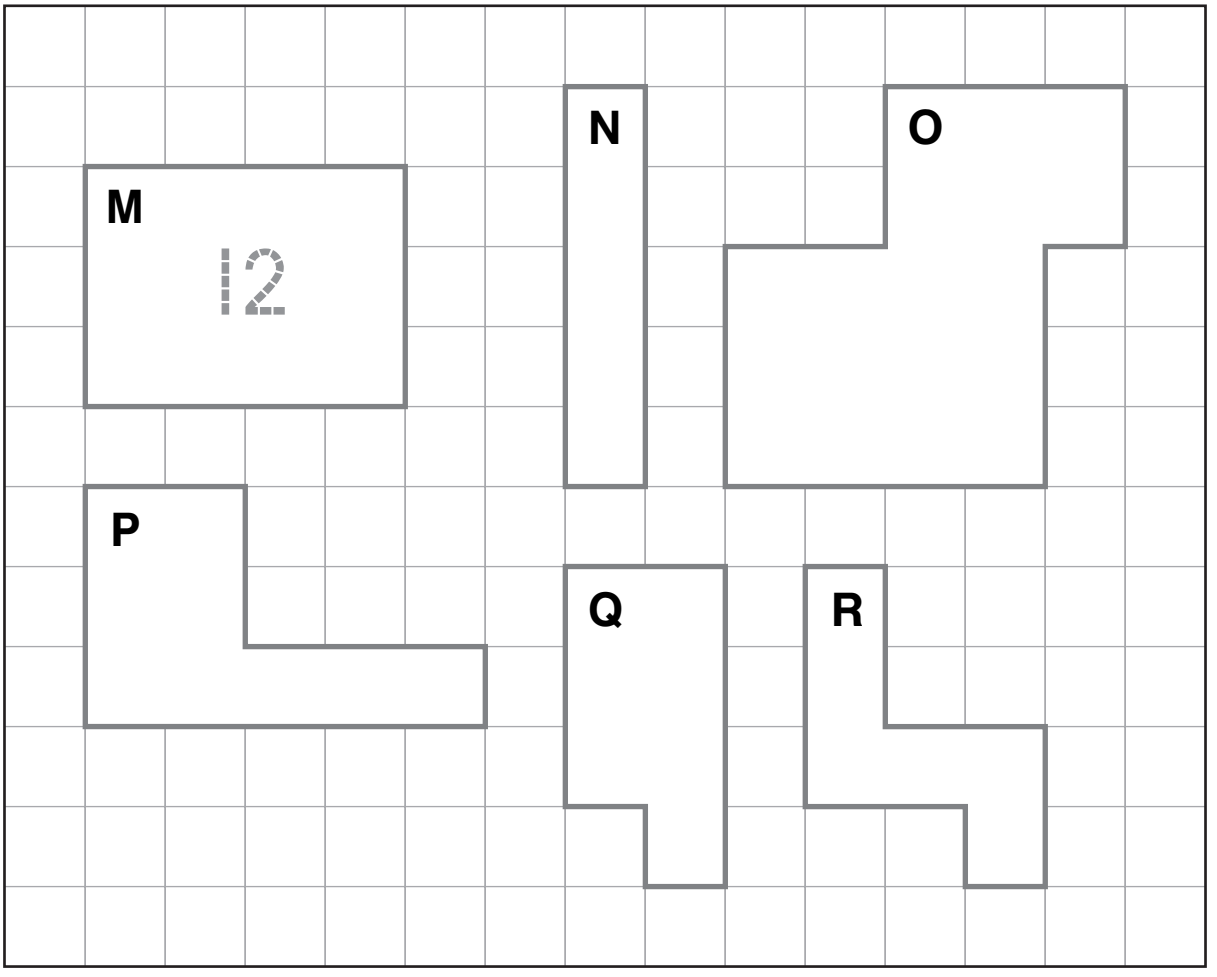

What is the area of each figure?

2. List the figures in order from smallest to largest area.

Figure		R				
Area	5					

© Education Development Center, Inc.

Name _____ Date _____

Practice
Lesson 9

Measuring Boxes and Rectangles

What is the length of each side?

1.

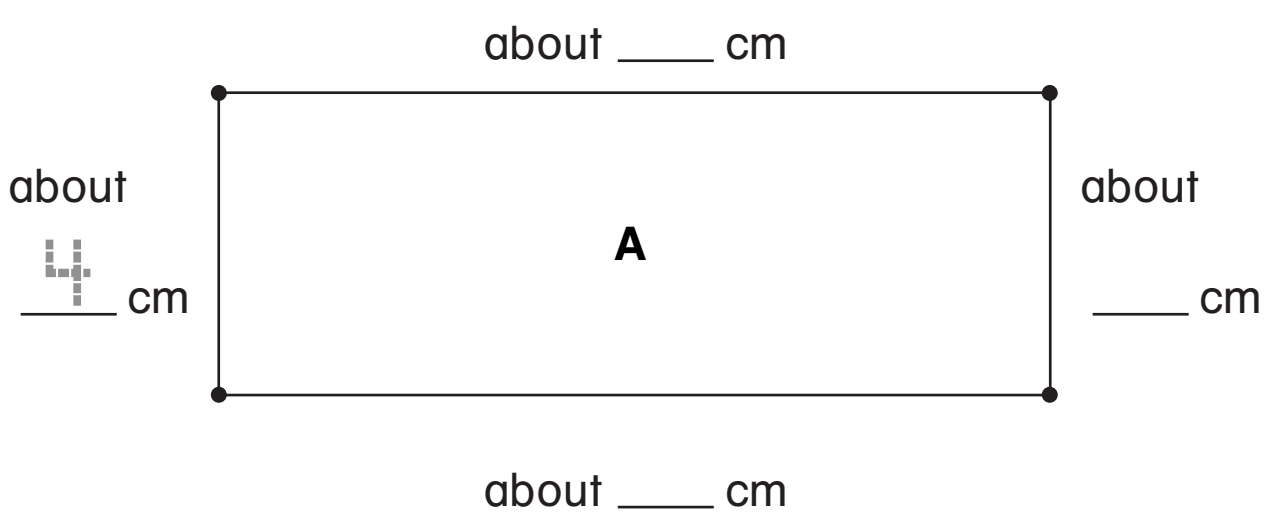

2.

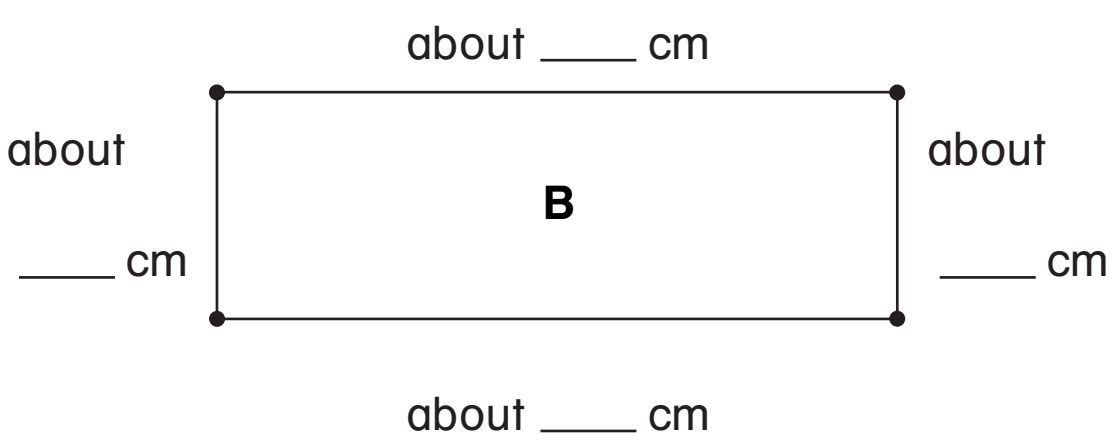

3. Will Rectangle A fit inside Rectangle B? _____

Will Rectangle B fit inside Rectangle A? _____

© Education Development Center, Inc.

Name _____ Date _____

Practice
Lesson 10

Introducing Capacity with Nonstandard Units

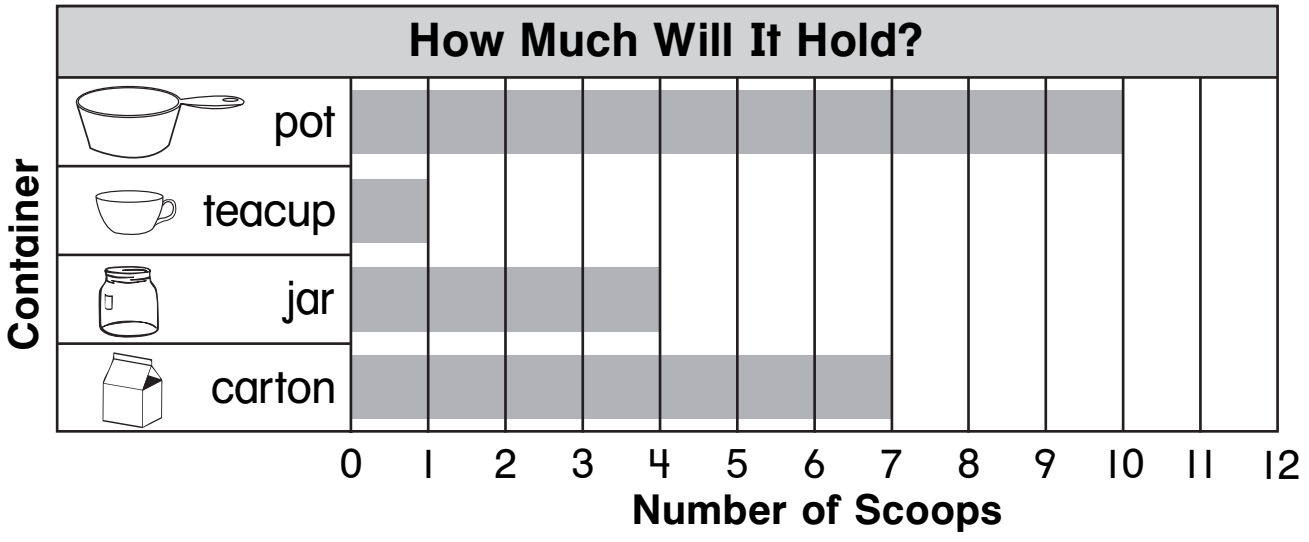

Sean uses scoops to measure how much each container will hold.

1. Which container holds the most? _____

2. How many more scoops does the carton hold than the jar? _____ more scoops

3. List the containers in order from holds the least to holds the most.

_____

_____

_____

_____

© Education Development Center, Inc.

Name _____ Date _____

Practice
Lesson 11

Measuring Capacity with Standard Units

Match to the best measurement in real life.

1. 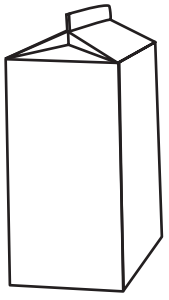

2. 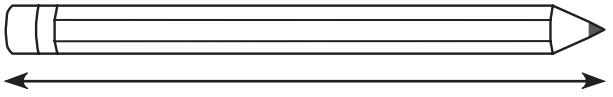

3. 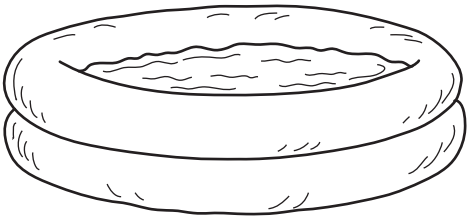

4. 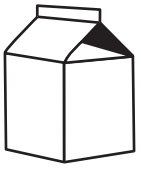

5. 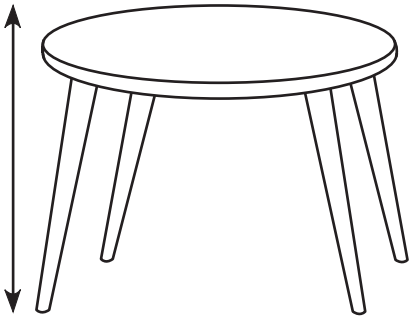

- 20 gallons
- 30 inches
- 1 pint
- 6 inches
- 2 quarts

© Education Development Center, Inc.