Name _____ Date _____

Extension
Lesson 1

Adding Number Sentences

Write the missing numbers and symbols.

1.

	10	+		=	18
+	10	+		=	12

2.

		+		=	24
+		+		=	16

3.

		+		=	25
+		+		=	31

© Education Development Center, Inc.

Name _____ Date _____

Extension
Lesson 2

Making Addition Easier

Write the missing numbers and symbols.

1.

	10	−		=	8
+	30	−		=	28

2.

		−		=	17
+		−		=	58

3.

		−		=	26
+		−		=	38

© Education Development Center, Inc.

Name _____ Date _____

Extension
Lesson 3

Solving Problems

1. Tara has 10 fish.
   They are orange or blue.
   She has 4 more orange fish than blue fish.

   How many fish are orange? _____ fish

   How many fish are blue? _____ fish

---

2. Dwayne plants 16 tulips.
   They are yellow or purple.
   He planted 8 more purple tulips
   than yellow ones.

   How many tulips are purple? _____ tulips

   How many tulips are yellow? _____ tulips

---

3. Keesha buys 15 stickers.
   They are round or square.
   She buys 3 more round stickers
   than square ones.

   How many stickers are round? _____ stickers

   How many stickers are square? _____ stickers

© Education Development Center, Inc.

Name _____ Date _____

Extension
Lesson 4

Writing Subtraction Stories

Complete or write a story for each subtraction sentence.

1. $8 - 3 = 5$

I had 8 library books.

I put _____ back on the shelf.

Now I have _____ library books.

2. $11 - 7 = 4$

_____

_____

_____

3. $9 - 5 = 4$

_____

_____

_____

© Education Development Center, Inc.

Name _____ Date _____

Extension
Lesson 5

More Problems to Solve

1. Aliya had 28 books.
She gave half of them to Sam.
Next she gave 6 books to Brooke.
Now how many books does each child have?

Aliya has _____ books.

Sam has _____ books.

Brooke has _____ books.

---

2. Hector drew 32 pictures.
He gave half of them to his teacher.
Next he gave 8 pictures to Flora.
Now how many pictures does each person have?

Hector has _____ pictures.

Hector's teacher has _____ pictures.

Flora has _____ pictures.

© Education Development Center, Inc.

Name _____ Date _____

Extension
Lesson 6

Change from a Dollar

Write and draw the change.

1. Alesha bought a ball for 12¢ and a ring for 15¢.
She paid with a dollar bill.

She got 73 ¢ change.

2. Fernando bought a ruler for 23¢ and a pencil for 17¢.
He paid with a dollar bill.

He got _____¢ change.

3. Serena bought a flower for 34¢ and a vase for 56¢.
She paid with a dollar bill.

She got _____¢ change.

© Education Development Center, Inc.

Name _____ Date _____

Extension
Lesson 7

Making Reasonable Stories

Complete the story.
Choose numbers to make it reasonable.

1. Jack is _____ years old.

   His dad is _____ years old.

   His mom is _____ years younger than his dad.

   170 **4** **63** **30** **127**

---

2. Kai is _____ feet tall.

   His sister is _____ feet shorter than he is.

   His sister is _____ feet tall.

   27 **6** **2** **4** **43**

---

3. David picked _____ pounds of apples.

   Marty picked half as many pounds of apples.

   Marty picked _____ pounds of apples.

   3 **12** **24** **122** **61**

© Education Development Center, Inc.

Name _____ Date _____

Extension
Lesson 8

Solving Puzzles with Many Solutions

Find a way to solve each puzzle.

1.

		50

2.

		20

3.

		40

4.

		80

© Education Development Center, Inc.