Name _____ Date _____

Practice
Lesson 1

Adding Number Sentences

Write the missing numbers and signs.

1.

	8	+	3	=	11
+	8	+	1	=	
	16	+			

2.

	10	+	5	=	
+	10	+	4	=	

3.

	12	+		=	18
+	12	+		=	16

© Education Development Center, Inc.

Name _____ Date _____

Practice
Lesson 2

Making Addition Easier

Write the missing numbers and signs.

1.

	10	−	2	=	
+	20	−	1	=	
	30	−	3	=	

2.

	36	−	0	=	
+	20	−	5	=	

3.

	50	−		=	49
+	40	−		=	38

© Education Development Center, Inc.

Name _____ Date _____

Practice
Lesson 3

Modeling Number Sentences and Stories

Write the number sentence and answer the question.

Kirit built 3 birdhouses in 4 days.
Then he built 12 more birdhouses in 2 weeks.

1. How many birdhouses did Kirit build?

3 + ☐ = ☐ _____ birdhouses

2. How many days did it take?

☐ + ☐ = ☐ _____ days

Katrina baked 12 muffins in 30 minutes.
Then she baked 18 more muffins in 1 hour.

3. How many muffins did Katrina bake?

☐ + ☐ = ☐ _____ muffins

4. How many minutes did it take?

☐ + ☐ = ☐ _____ minutes

© Education Development Center, Inc.

Name _____ Date _____

Practice
Lesson 4

Making Subtraction Easier

Draw the jump.
Complete the number sentence.

1.

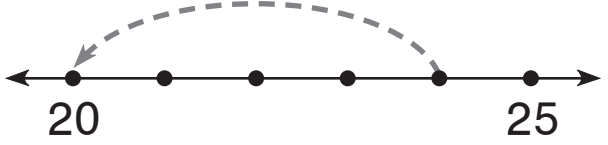

24 − 4 = 20

2.

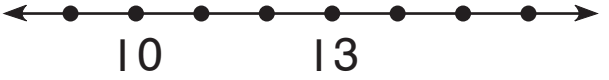

16 − ☐ = 10

3.

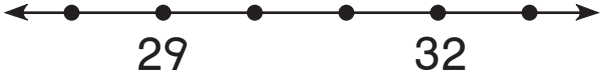

☐ − 2 = 30

4.

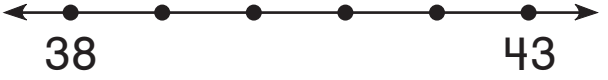

43 − 3 = ☐

Write a number sentence and answer the question.

5. Marita had 68¢.
She spent 1 dime on a whistle.
How much money did she have left?

☐ − ☐ = ☐

_____¢

© Education Development Center, Inc.

Name _____ Date _____

Practice
Lesson 5

Subtraction That Changes the Tens Digit

Draw the jump.
Complete the number sentence.

1.

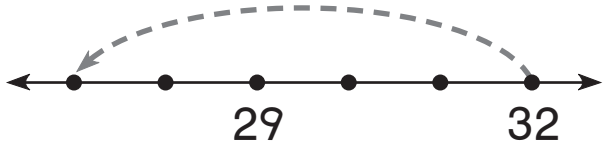

32 − 5 = 27

2.

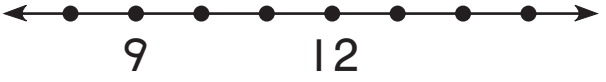

15 − ☐ = 9

3.

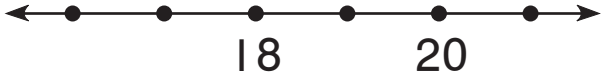

21 − ☐ = 18

4.

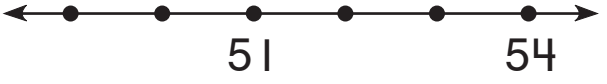

☐ − 5 = 49

Write the number sentence and answer the question.

5. It was 65°F outside at noon.
It was 6°F cooler after school.
What was the temperature after school?

☐ − ☐ = ☐

_____ °F

© Education Development Center, Inc.

Name _____ Date _____

Practice
Lesson 6

Change from a Dollar

Write the missing amounts.
Use base-ten blocks to help.

1.

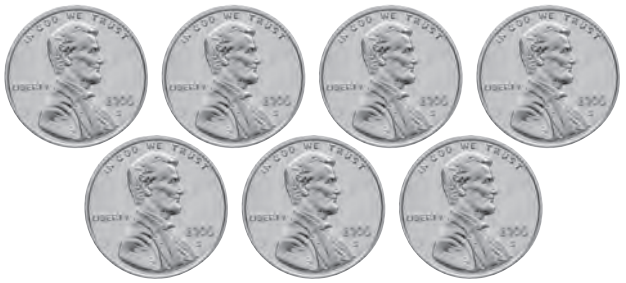

Ryan spent this money.

7 ¢

He paid with a dollar bill. He got 93 ¢ change.

2.

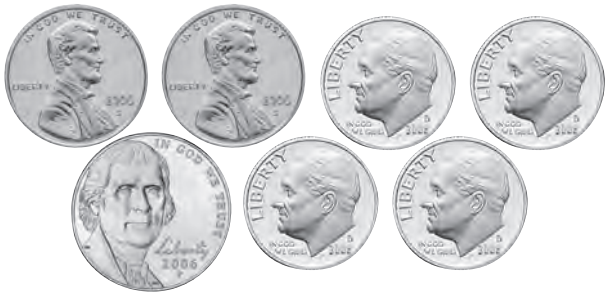

Mika spent this money.

_____ ¢

She paid with a dollar bill. She got _____ ¢ change.

3.

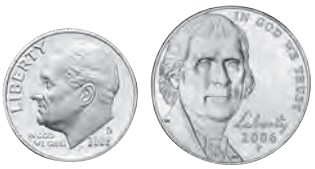

This is my change from $1.

15 ¢

I spent _____ ¢.

4.

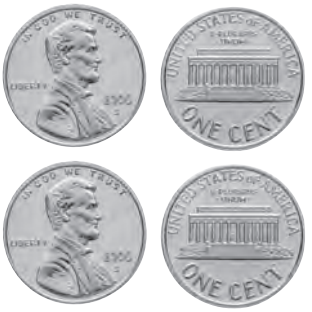

This is my change from $1.

_____ ¢

I spent _____ ¢.

© Education Development Center, Inc.

Name _____ Date _____

Practice
Lesson 7

Is This Story Reasonable?

Solve. Is the story reasonable?
Circle *yes* or *no.*

1. Josh made 14 peanut butter sandwiches and 15 cheese sandwiches for his lunch.

   Josh made _____ sandwiches for lunch.

   Is this story reasonable? yes no

2. Chita ate twice as many peaches as her brother. Her brother ate 2 peaches in one day.

   Chita ate _____ peaches in one day.

   Is this story reasonable? yes no

3. Write a reasonable story for 18 − 7.

   _____

   _____

   _____

   _____

© Education Development Center, Inc.

Name _____ Date _____

Practice
Lesson 8

Solving Puzzles with Many Solutions

Solve each puzzle.

1.

20		35
	30	50
40	45	

2.

15		25
	4	34
45	14	

3. Find two ways to solve the puzzle.

		30
		25
10	45	

		30
		25
10	45	

© Education Development Center, Inc.