Name _____ Date _____ **Activity Master 15**

# Missing Numbers

## What numbers are missing?

**1.**

| | | |
|---|---|---|
| 3 | | |
| | 3 | |
| | 3 | 9 |

**2.**

| | | |
|---|---|---|
| | 1 | |
| 2 | | 8 |
| | | 10 |

**3.**

| | | |
|---|---|---|
| 2 | | 2 |
| | | |
| | 4 | 7 |

**4.**

| | | |
|---|---|---|
| 0 | | |
| | | 3 |
| 1 | | 6 |

**5.**

| | | |
|---|---|---|
| | | 7 |
| | 1 | |
| 6 | | 10 |

**6.**

| | | |
|---|---|---|
| | | 5 |
| | 3 | |
| | 6 | 8 |

© Education Development Center, Inc.

Name _____ Date _____

Activity Master 16

# Blank Cross Number Puzzles

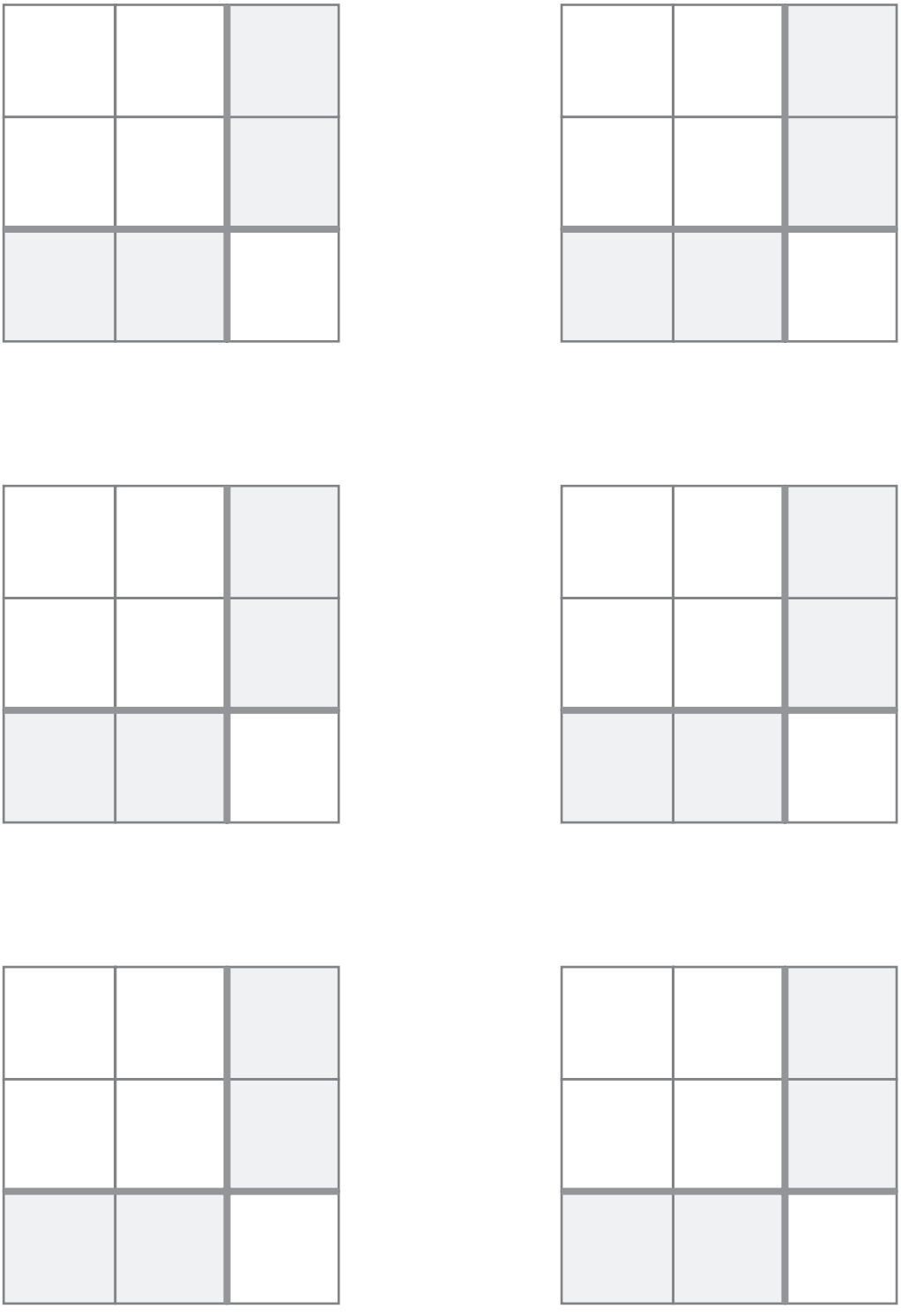

© Education Development Center, Inc.

Name _____ Date _____ **Activity Master 17**

# Turtle Pond

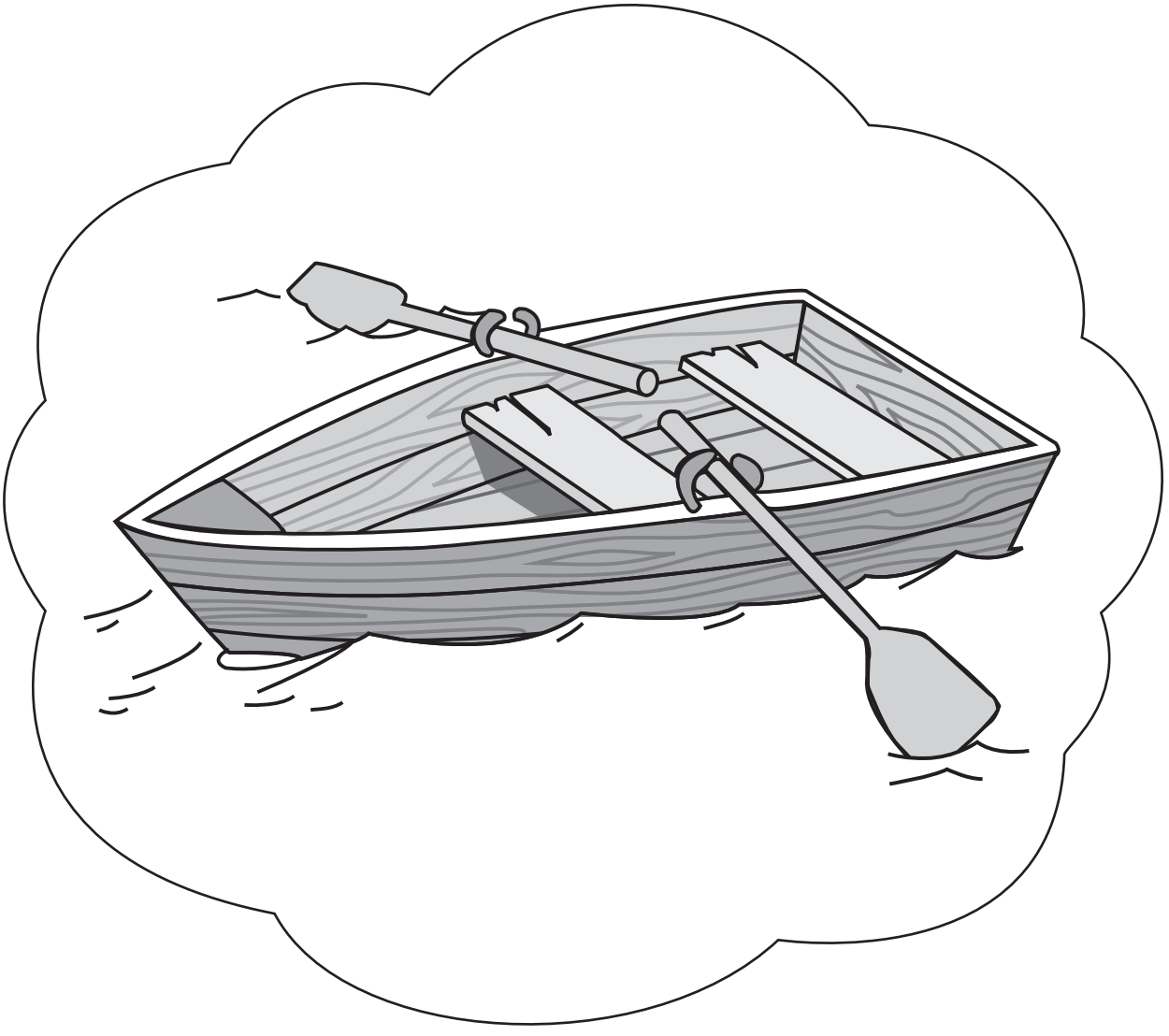

_____

_____

_____

_____

© Education Development Center, Inc.

Name _____ Date _____ **Activity Master 18**

# Subtraction Stories

**1.** _____ has _____ counters.

_____ has _____ counters.

Who has more? _____

How many more? _____

_____

---

**2.** _____ had _____ counters,

and then gave _____ to _____.

Now _____ has _____ counters left.

_____

---

**3.** There are _____ counters. _____ are red.
The rest are blue.

There are _____ blue counters.

_____

© Education Development Center, Inc.