Name _____ Date _____

Practice
Lesson 1

Introducing the Cross Number Puzzle

What numbers are missing?

1.

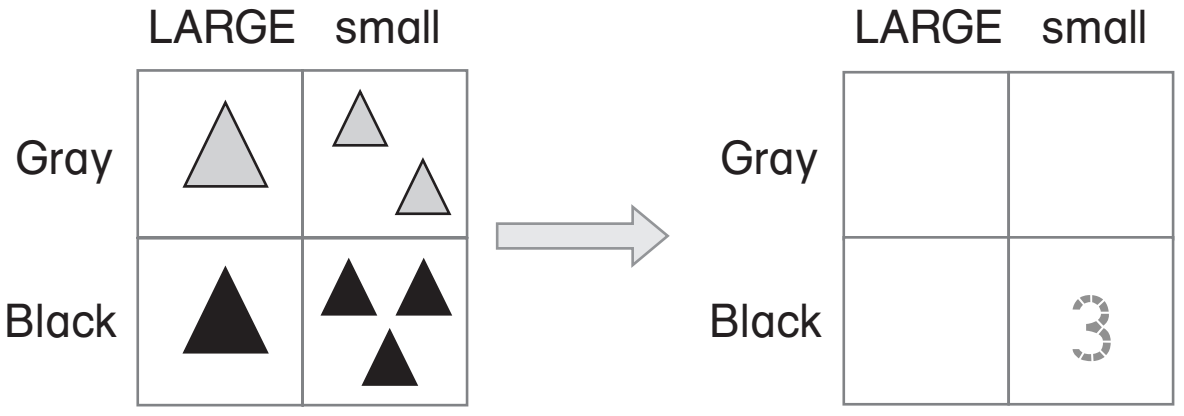

2.

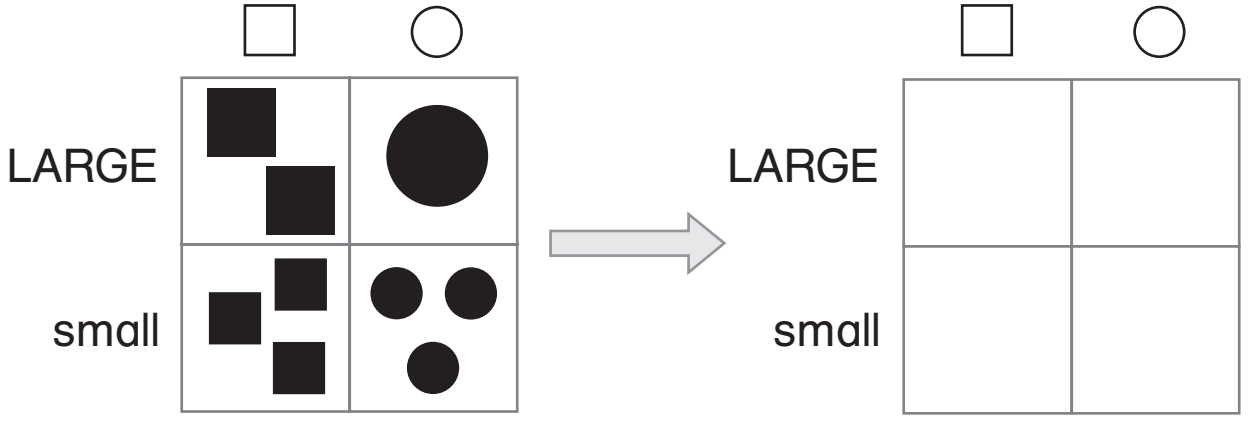

© Education Development Center, Inc.

Name _____ Date _____

Practice
Lesson 2

Using Cross Number Puzzles to Add

Write a number sentence for each row.

1.

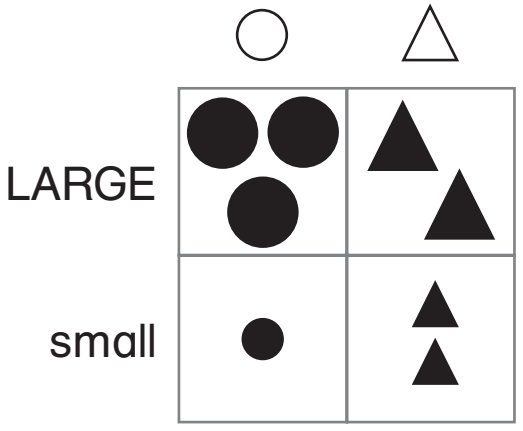

3 + 2 = _____

_____ + _____ = _____

2.

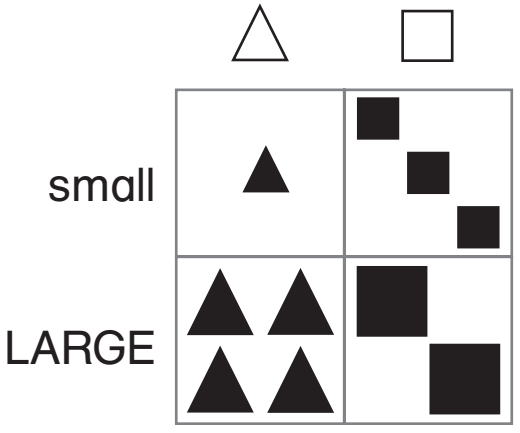

_____ + _____ = _____

_____ + _____ = _____

3.

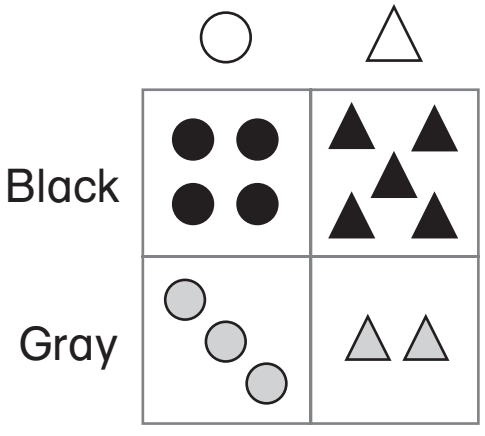

_____ + _____ = _____

_____ + _____ = _____

© Education Development Center, Inc.

Name _____ Date _____

Practice
Lesson 3

Exploring Missing Addends

What numbers are missing?

1.

4	1	5
0		1
4		

$\boxed{4} + 1 = 5$

$0 + \square = 1$

$$\begin{array}{r} \boxed{4} \\ +\ 0 \\ \hline 4 \end{array} \qquad \begin{array}{r} 1 \\ +\ \square \\ \hline \square \end{array}$$

2.

2		4
	4	4
2	6	

$2 + \square = 4$

$\square + 4 = 4$

$$\begin{array}{r} 2 \\ +\ \square \\ \hline 2 \end{array} \qquad \begin{array}{r} \square \\ +\ 4 \\ \hline 6 \end{array}$$

3.

	1	3
3		4

$\square + 1 = 3$

$3 + \square = 4$

$$\begin{array}{r} \square \\ +\ 3 \\ \hline \square \end{array} \qquad \begin{array}{r} 1 \\ +\ \square \\ \hline \square \end{array}$$

© Education Development Center, Inc.

Name _____ Date _____

Practice
Lesson 4

Practice with Cross Number Puzzles

What numbers are missing?

1.

0	1	
4		7

2.

2	0	
2		
	4	

3.

0		3
	1	
1		

4.

	3	5
2		
	4	

5.

	3	
		1
2		6

6.

		2
4		
	4	9

© Education Development Center, Inc.

Name _____ Date _____

Practice
Lesson 5

Sums of 10

Complete each puzzle. Use the puzzle to complete the number sentence.

1.

1	2	3
4	3	
5		

5 + _____ = 3 + _____

2.

5	1	
	3	10

_____ + 3 = _____ + _____

3.

0		
	1	
8		10

8 + _____ = _____ + _____

© Education Development Center, Inc.

Name _____ Date _____

Practice
Lesson 6

Addition Stories

Solve each problem. Show your work with pictures, numbers, or words.

1. Mia drew 4 circles and 2 squares.
How many shapes did she draw?

_____ shapes

2. 5 children were at a party.
Then 3 more joined them.
How many children are at the party now?

_____ children

3. All fish in a tank are blue or gold.
7 fish are blue. 3 fish are gold.
How many fish are in the tank?

_____ fish

© Education Development Center, Inc.

Name _____ Date _____

Practice
Lesson 7

Subtraction Stories

Solve each problem. Show your work with pictures, numbers, or words.

1. There are 6 ducks in a pond. 3 swim away.
   How many ducks are left?

   _____ ducks

2. Rita has 4 sweaters.
   2 have zippers.
   The rest have buttons.
   How many sweaters have buttons?

   _____ sweaters

3. Lou takes out 9 books from the library.
   Kim takes out 4 books.
   How many more books did Lou take out than Kim?

   _____ more books

© Education Development Center, Inc.