Name _____ Date _____

Activity Master 63

Sorting Machine

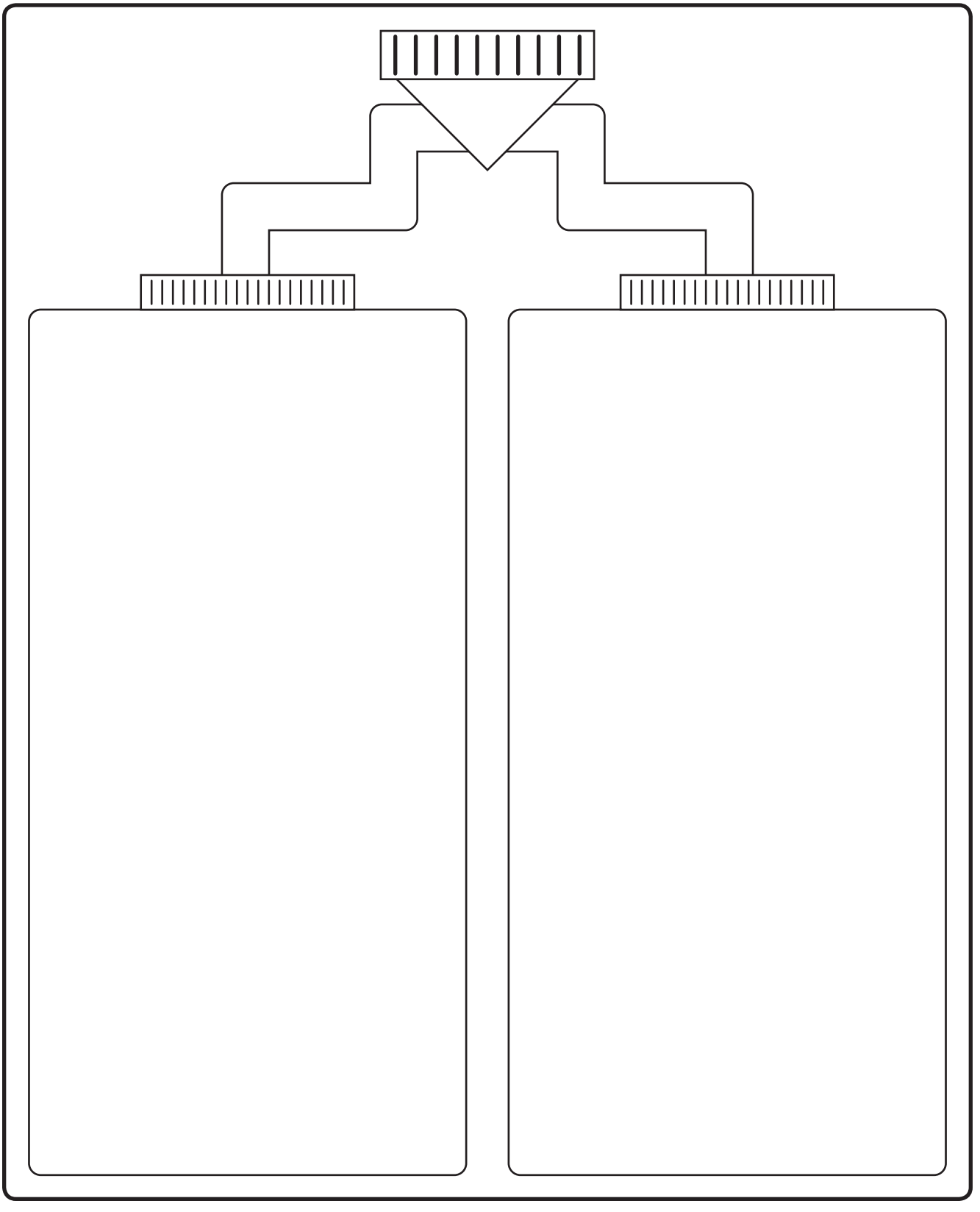

© Education Development Center, Inc.

Name _____ Date _____

Activity Master 64

Figure Cards

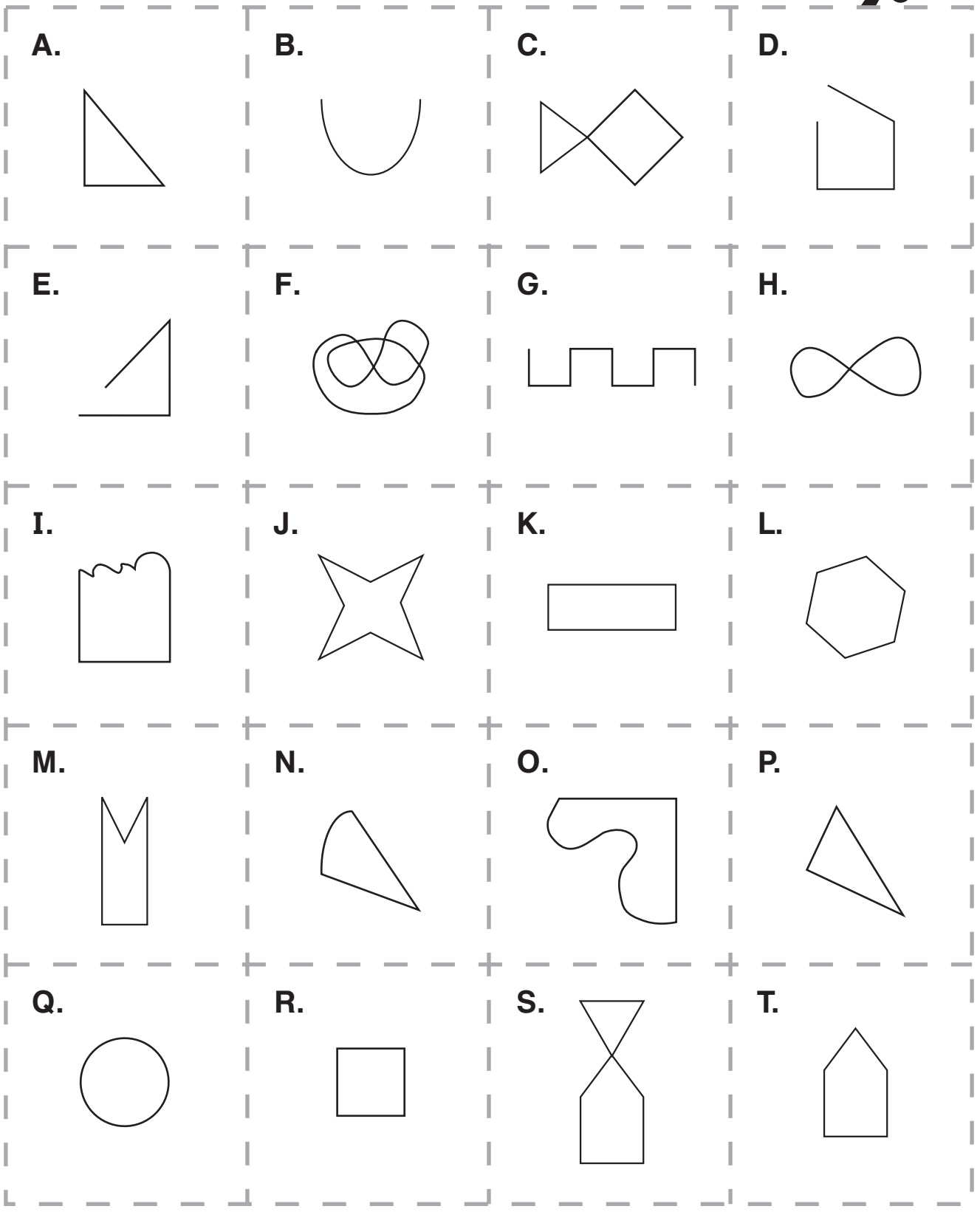

© Education Development Center, Inc.

Name _____ Date _____

Activity Master 65

Drawing Figures

A.

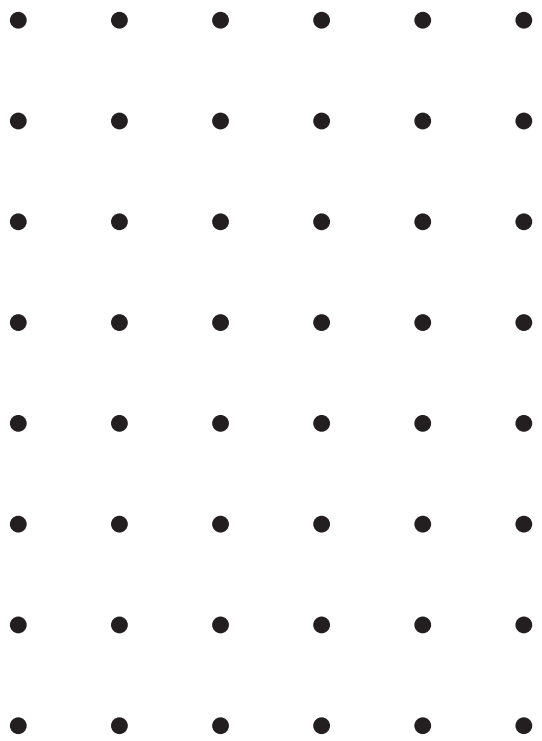

B.

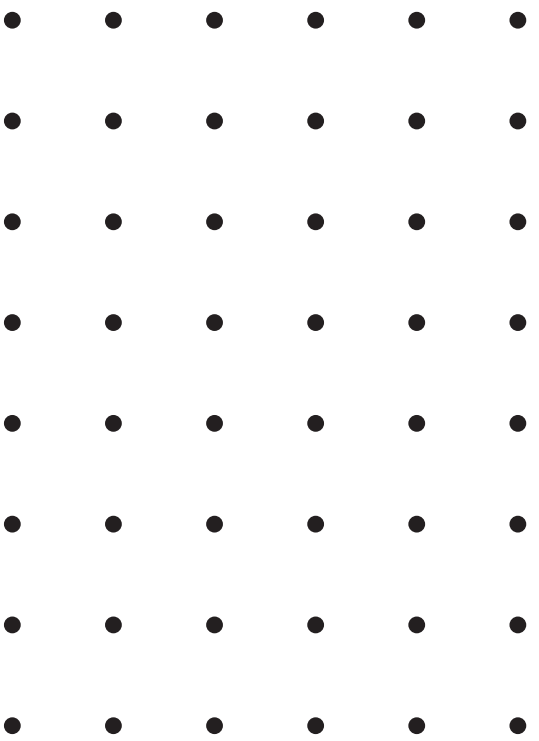

C.

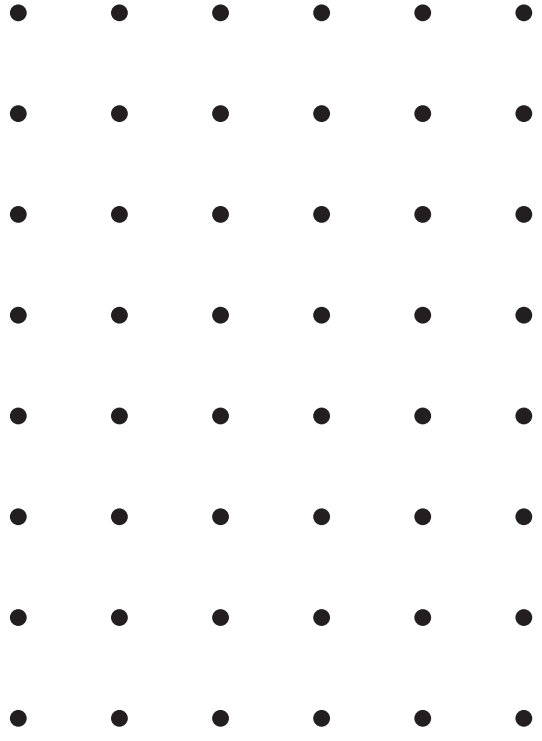

D.

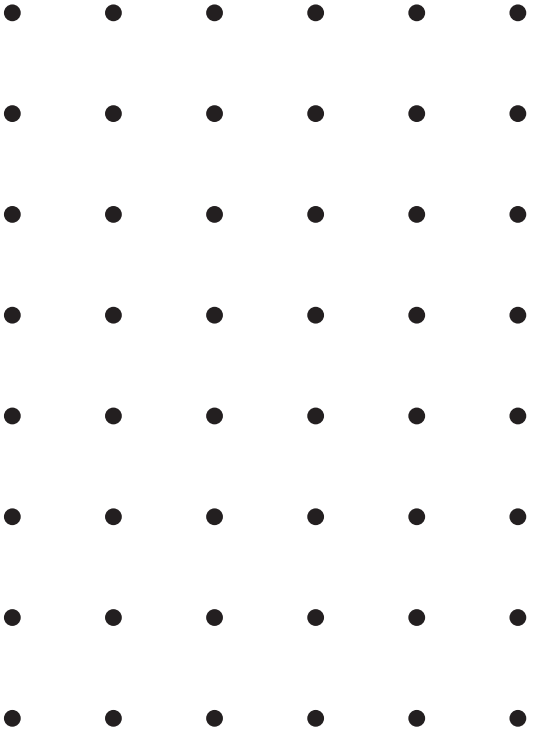

© Education Development Center, Inc.

Name _____ Date _____

Activity Master 66

Squares for Building Polygons

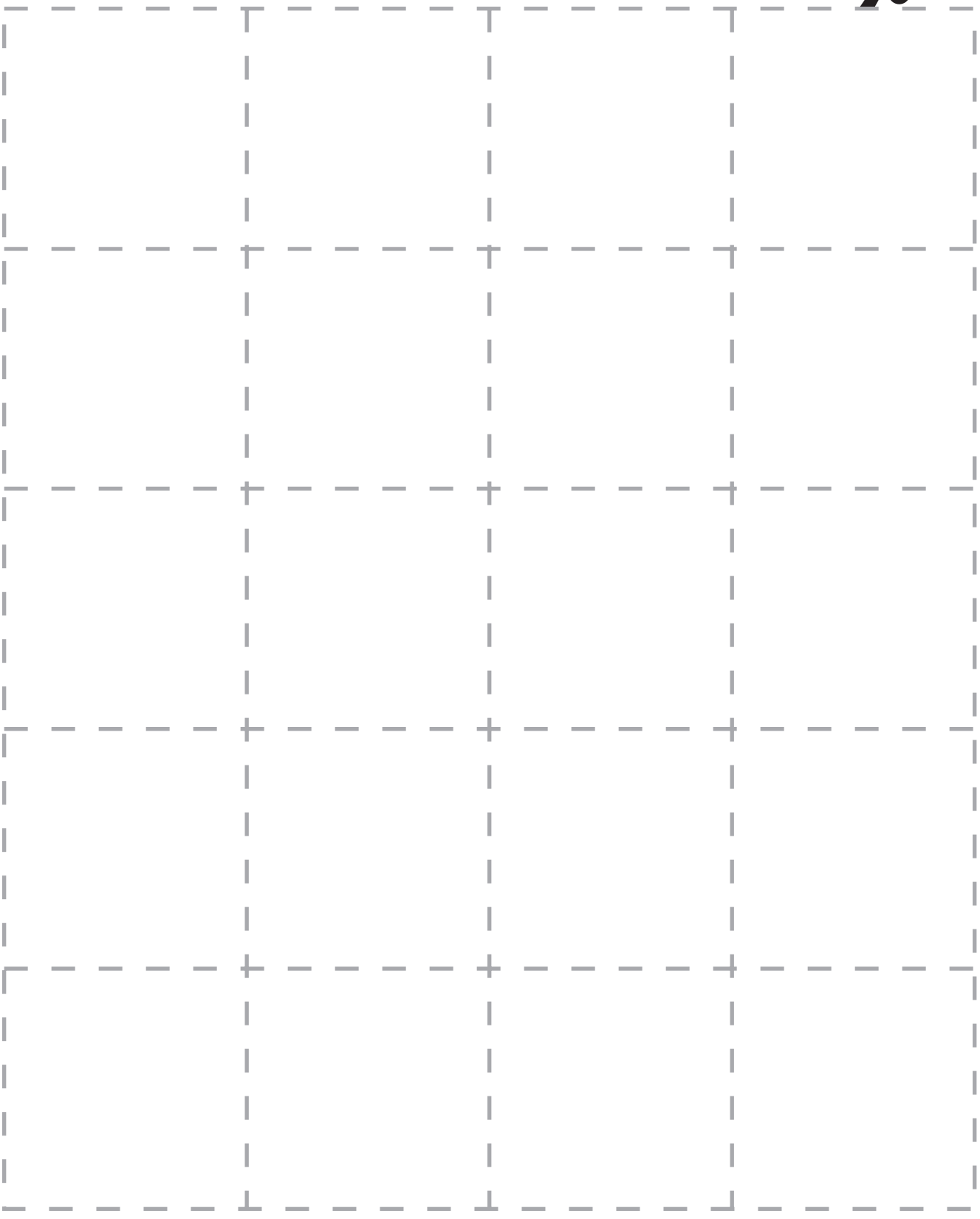

© Education Development Center, Inc.

Name _____ Date _____ **Activity Master 67**

Similar Figures

Circle the pairs of figures that are similar.
Put an X on the pairs that are *not* similar.

1.

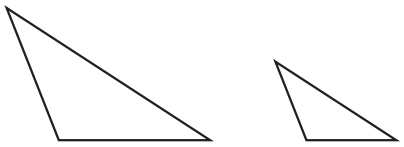

2.

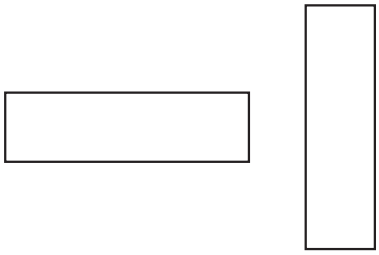

3.

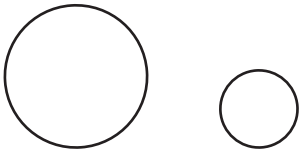

4.

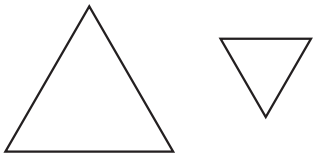

5.

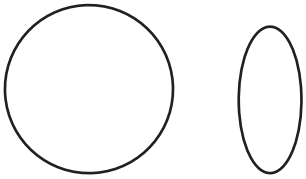

6.

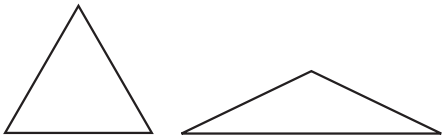

7.

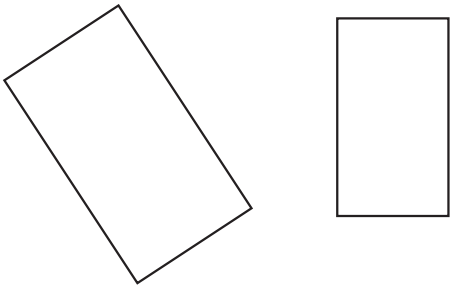

8.

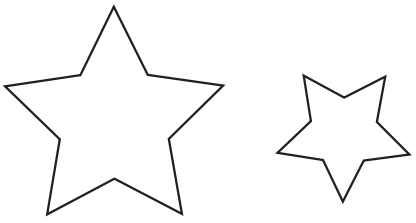

© Education Development Center, Inc.

Name _____ Date _____

Activity Master 68

Right Triangles

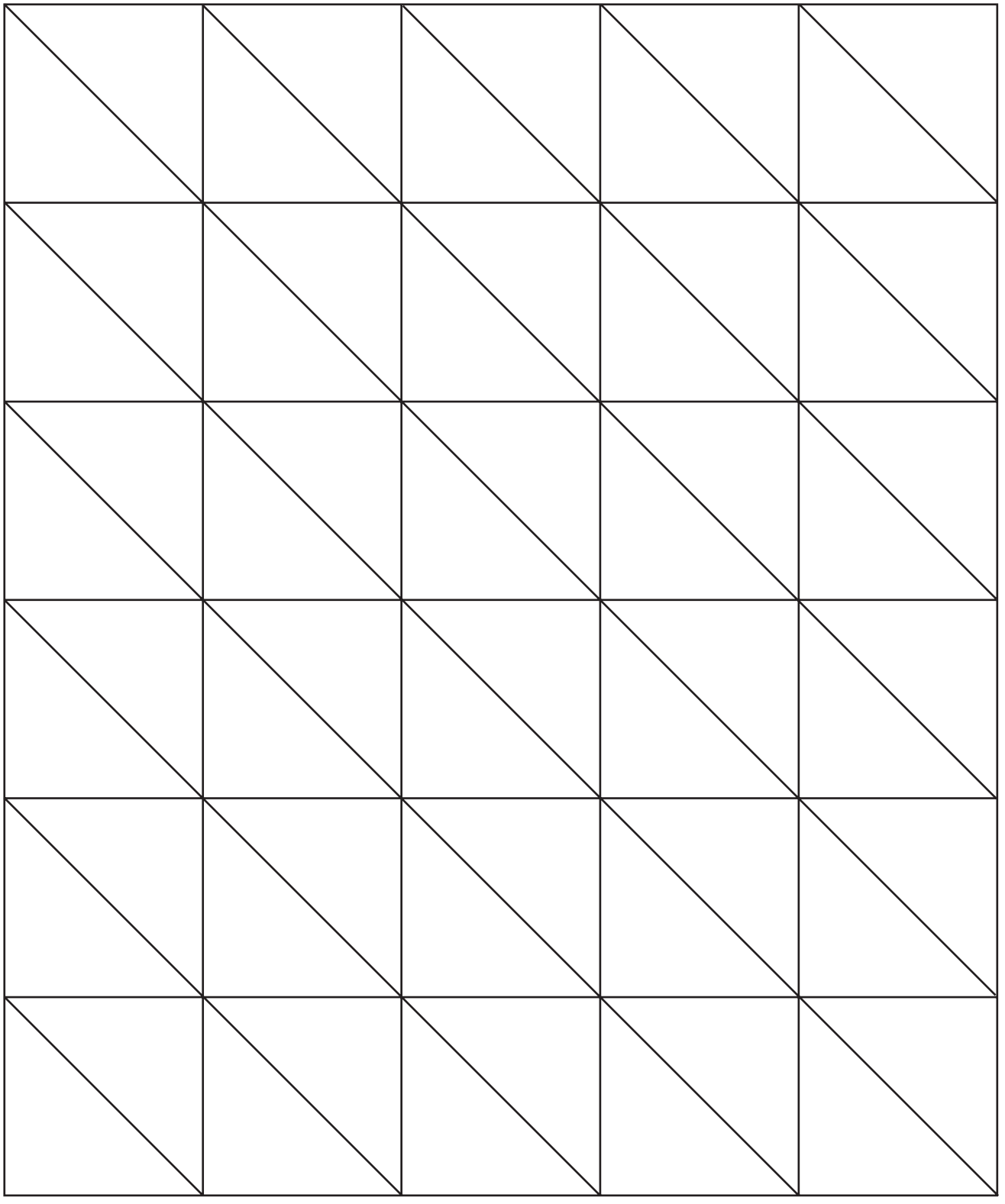

© Education Development Center, Inc.

Name _____ Date _____

Activity Master 69

Equilateral Triangles

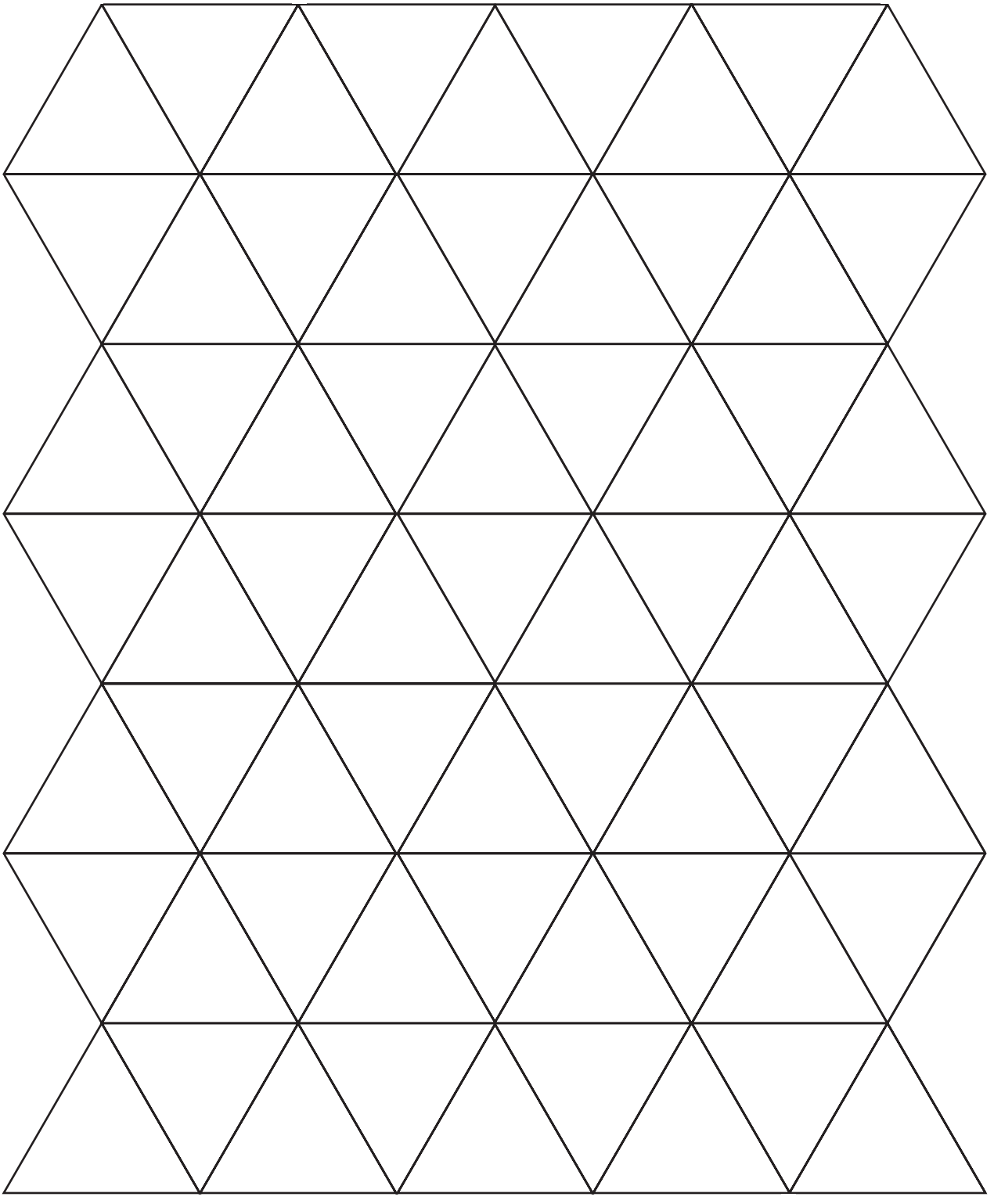

© Education Development Center, Inc.

Name _____ Date _____

Activity Master 70

Bee Cards

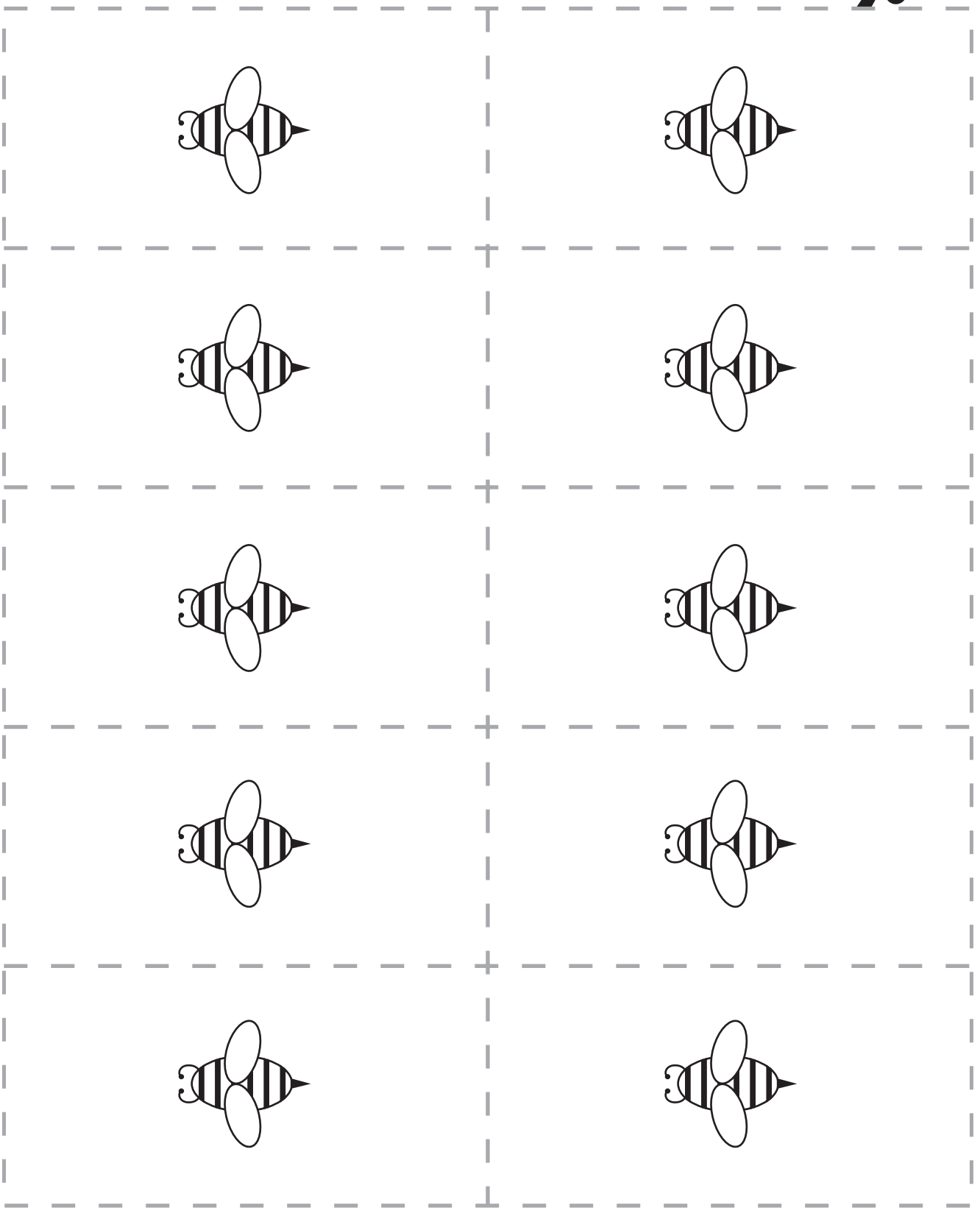

© Education Development Center, Inc.

Name _____ Date _____

Activity Master 71

Possibili-bees

1.

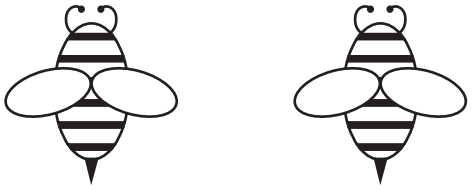

2.

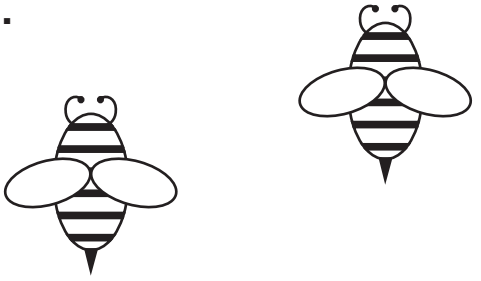

3.

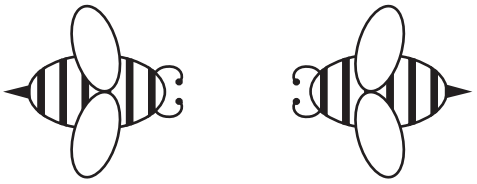

4.

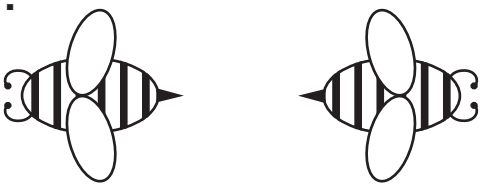

5.

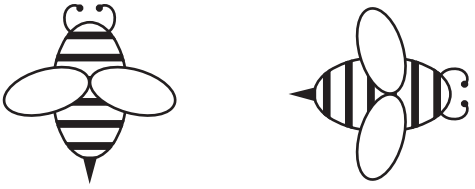

6.

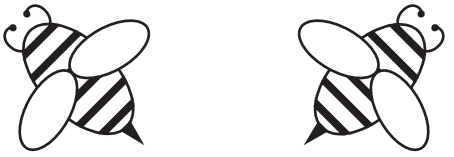

7.

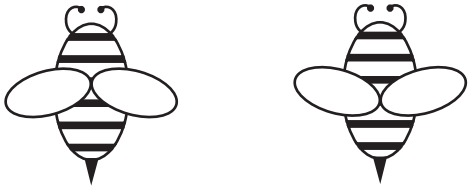

8.

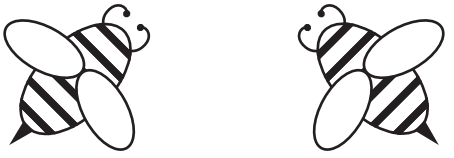

9.

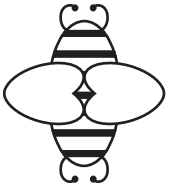

10.

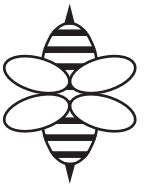

© Education Development Center, Inc.

Name _____ Date _____ **Activity Master 72**

Drawing Reflections

Draw the reflection of each figure.

1.

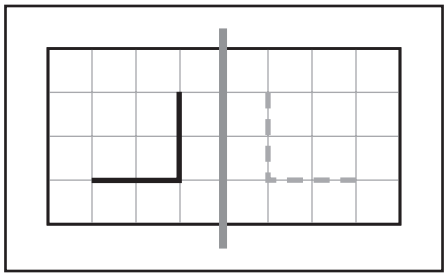

2.

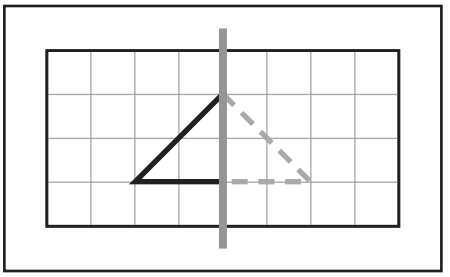

3.

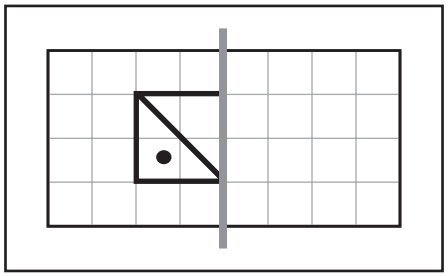

4.

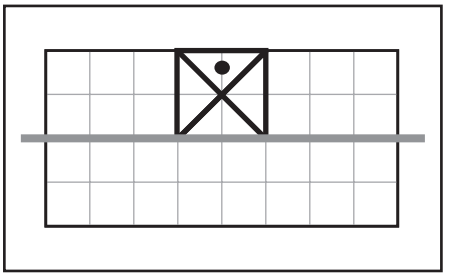

5.

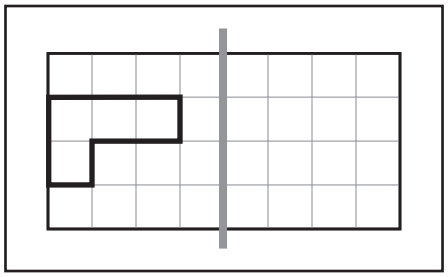

6.

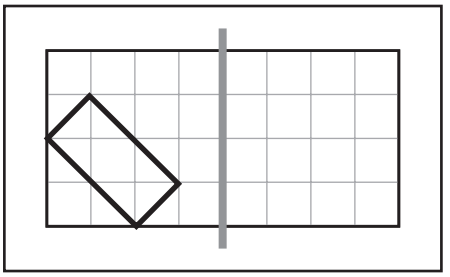

7.

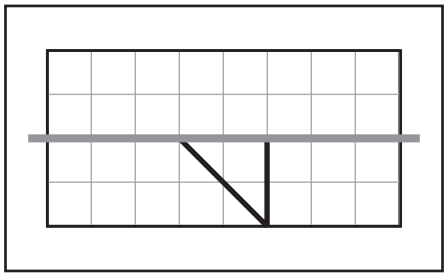

8.

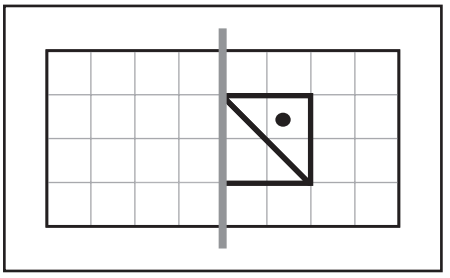

9.

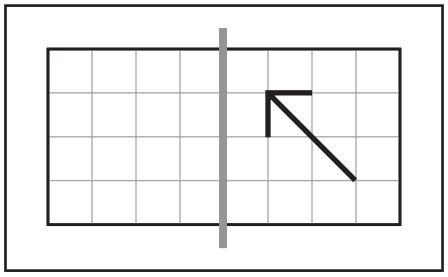

10.

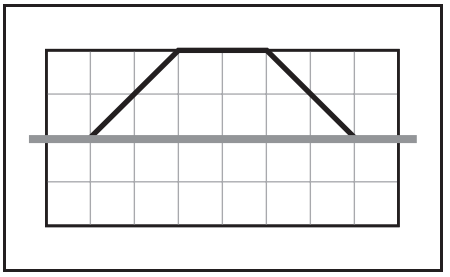

© Education Development Center, Inc.

Name _____ Date _____

Activity Master 73

Polygon Cards

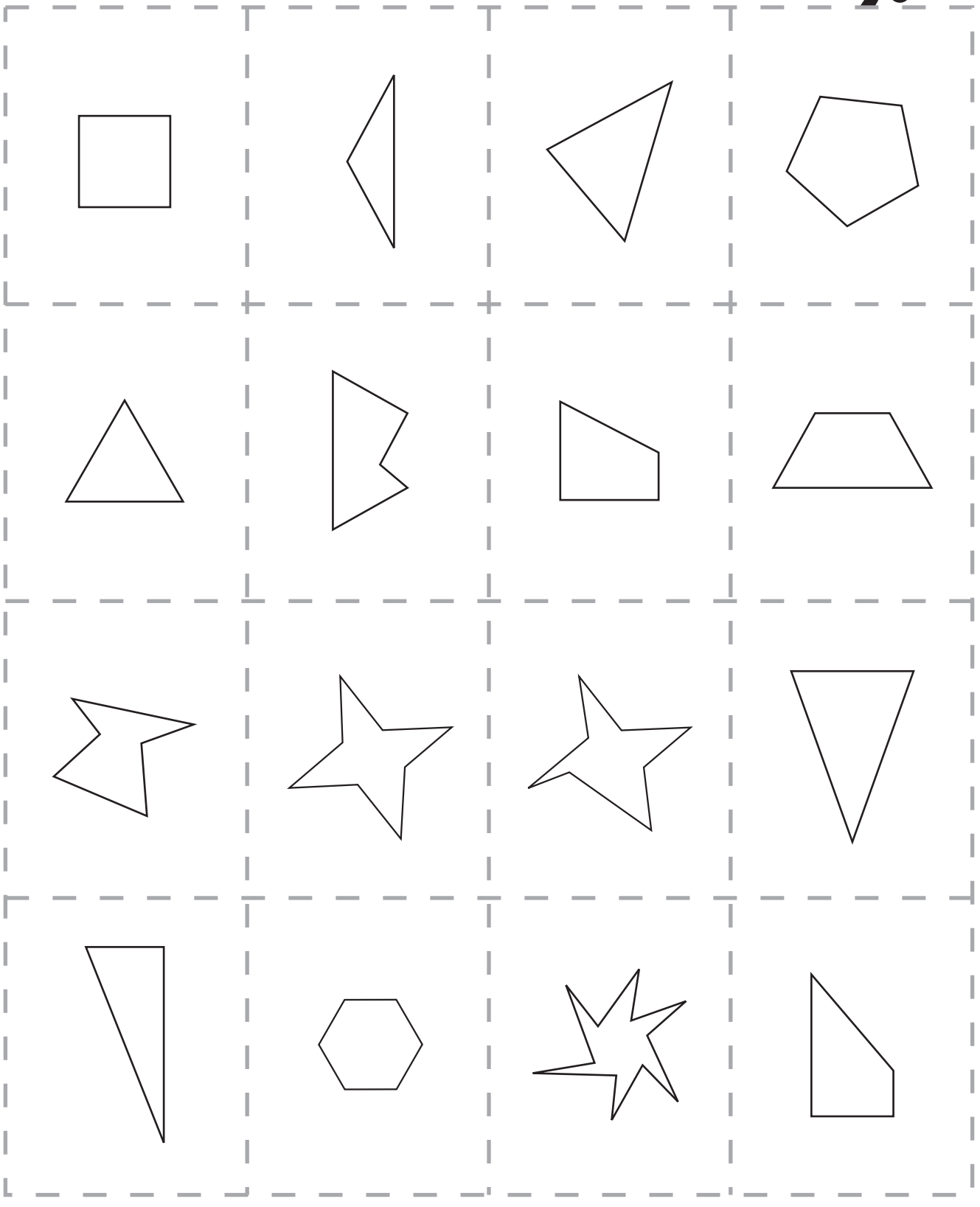

© Education Development Center, Inc.

Name _____ Date _____

Activity Master 74

Looking for Mirror Lines

1. 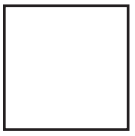

2. 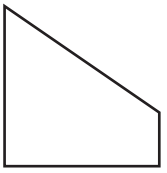

3. 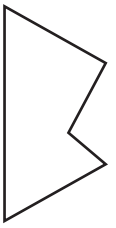

4. 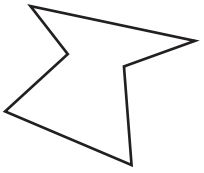

5. 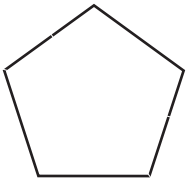

6. 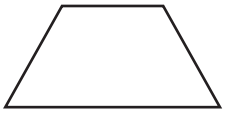

7. 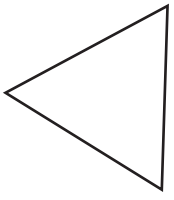

8. 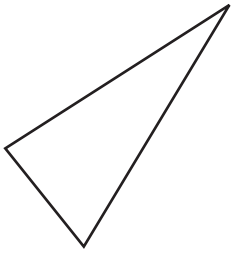

9. 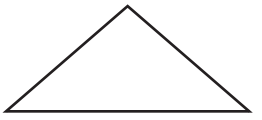

10. 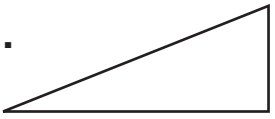

11. 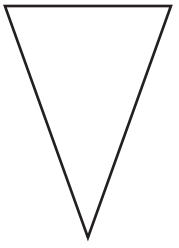

12. 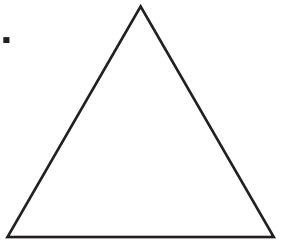

© Education Development Center, Inc.

Name _____ Date _____

Activity Master 75

Centimeter Grid Paper

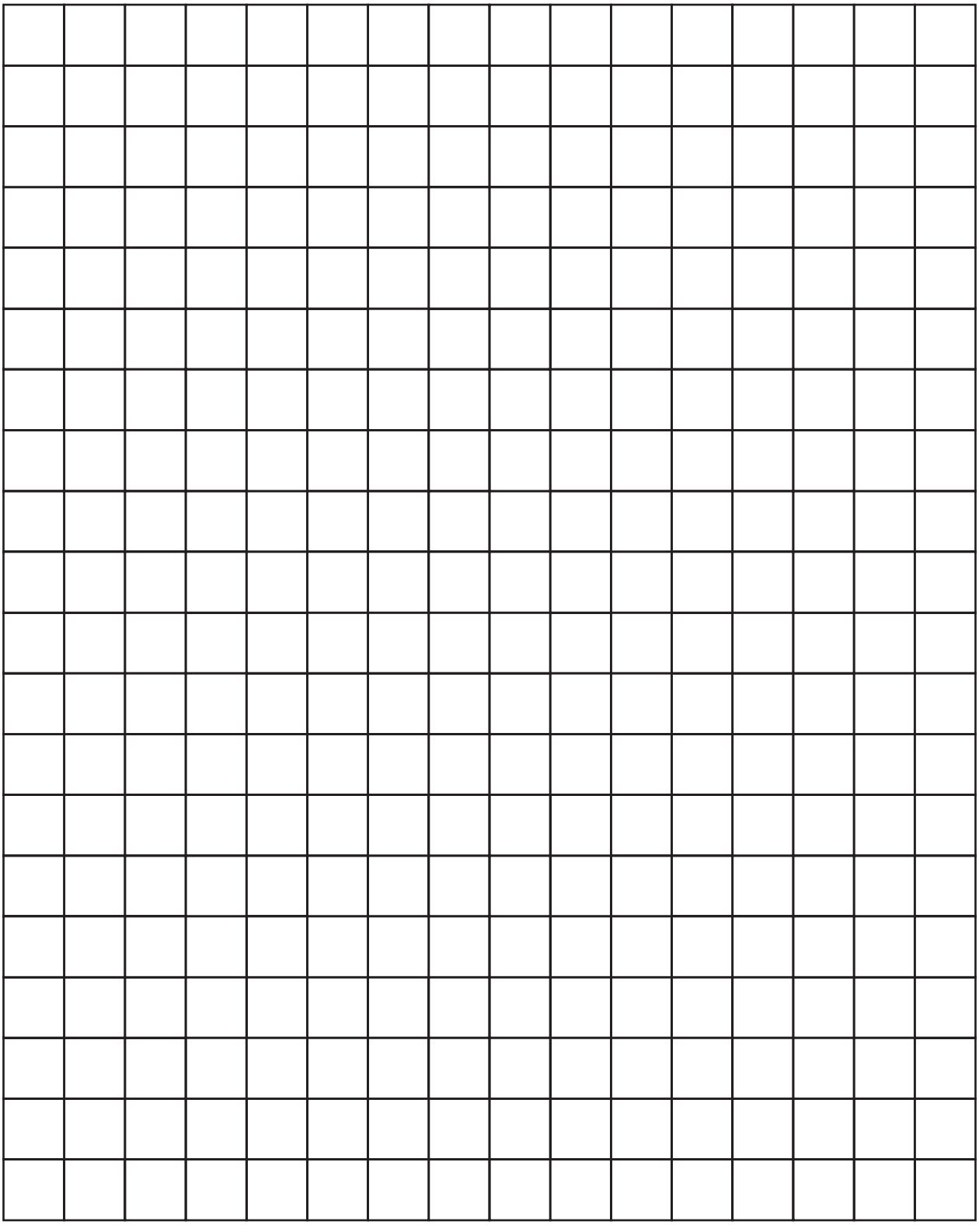

© Education Development Center, Inc.

Name _____ Date _____

Activity Master 76

Shorter Path Gameboard

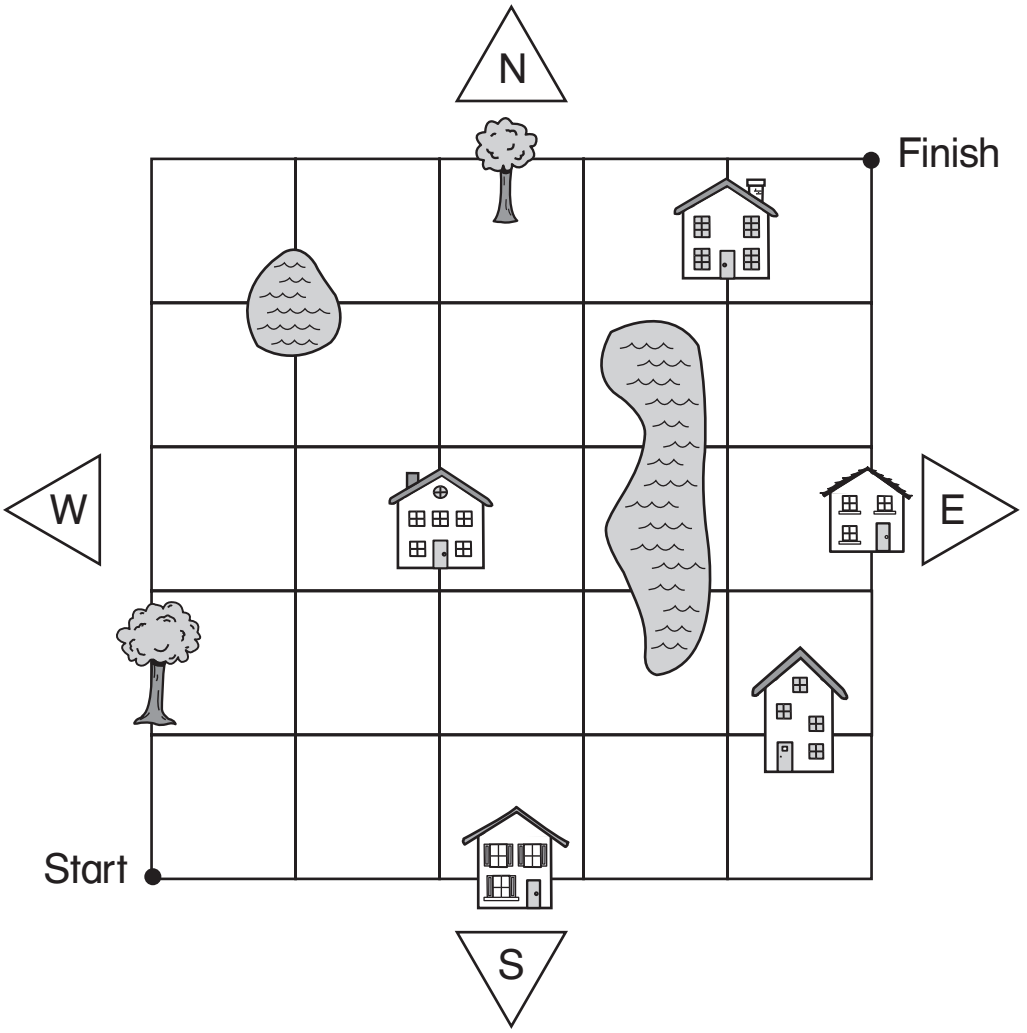

Player 1

_____ _____ _____ _____

_____ _____ _____ _____

_____ _____ _____ _____

_____ _____ _____ _____

Player 2

_____ _____ _____ _____

_____ _____ _____ _____

_____ _____ _____ _____

_____ _____ _____ _____

© Education Development Center, Inc.

Name _____ Date _____

Activity Master 77

Where Is the Dog? Gameboard

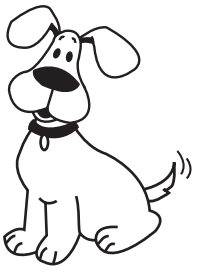

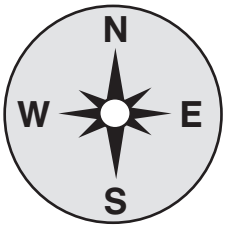

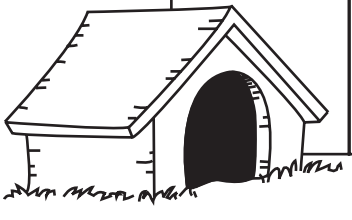

© Education Development Center, Inc.