Name _____ Date _____

Practice
Lesson 1

Place Value and Expanded Form

Write a number that matches the description.

1. 100,000 + 40,000 + 7,000 + 500 + 40 + 3 = 147,543
2. My hundreds digit > my hundred-thousands digit. 843, ____ 80
3. I'm a five-digit number and my tens digit equals my thousands digit. _____
4. I'm even and my hundreds digit equals my tens digit. _____
5. 40,000 + 6,000 + 300 + 70 + 5 = _____
6. 900,000 + 40,000 + 1,000 + 80 + 7 = _____
7. My ten-thousands digit is odd. _____
8. My hundreds digit is 0. _____
9. The sum of my digits is 24. _____

Test Prep

10. Leno, Janet, and Javius have 31 cards in all. Leno has 18 cards. Javius has 5 cards. How many cards does Janet have?

A. 8 **C.** 18

B. 13 **D.** 23

© Education Development Center, Inc.

Name _____ Date _____

Practice
Lesson 2

Breaking Up Numbers to Add

Complete the addition sentences. If it helps, break up the numbers.

1
$$\begin{array}{c} 39 \\ + \\ 14 \\ \hline \square \end{array} \begin{array}{c} = \\ + \\ = \\ \hline = \end{array} \begin{array}{c} \square \\ + \\ \square \\ \hline \square \end{array} \begin{array}{c} + \\ + \\ + \\ \hline + \end{array} \begin{array}{c} \square \\ + \\ \square \\ \hline \square \end{array}$$

2
$$\begin{array}{c} 45 \\ + \\ 149 \\ \hline \square \end{array} \begin{array}{c} = \\ + \\ = \\ \hline = \end{array} \begin{array}{c} \square \\ + \\ \square \\ \hline \square \end{array} \begin{array}{c} + \\ + \\ + \\ \hline + \end{array} \begin{array}{c} \square \\ + \\ \square \\ \hline \square \end{array} \begin{array}{c} + \\ + \\ + \\ \hline + \end{array} \begin{array}{c} \square \\ + \\ \square \\ \hline \square \end{array}$$

3
$$\begin{array}{c} 238 \\ + \\ 144 \\ \hline \square \end{array} \begin{array}{c} = \\ + \\ = \\ \hline = \end{array} \begin{array}{c} \square \\ + \\ \square \\ \hline \square \end{array} \begin{array}{c} + \\ + \\ + \\ \hline + \end{array} \begin{array}{c} \square \\ + \\ \square \\ \hline \square \end{array} \begin{array}{c} + \\ + \\ + \\ \hline + \end{array} \begin{array}{c} \square \\ + \\ \square \\ \hline \square \end{array}$$

4
$$\begin{array}{c} 749 \\ + \\ 182 \\ \hline \square \end{array} \begin{array}{c} = \\ + \\ = \\ \hline = \end{array} \begin{array}{c} \square \\ + \\ \square \\ \hline \square \end{array} \begin{array}{c} + \\ + \\ + \\ \hline + \end{array} \begin{array}{c} \square \\ + \\ \square \\ \hline \square \end{array} \begin{array}{c} + \\ + \\ + \\ \hline + \end{array} \begin{array}{c} \square \\ + \\ \square \\ \hline \square \end{array}$$

Test Prep

5 Anja took a survey of how many books her friends read during the summer. She recorded the information in a table. In which month were the most books read? Explain how you know.

_____

_____

_____

NUMBER OF BOOKS READ

Friend	June	July	August
Beth	2	5	3
Tim	6	1	4
Toya	3	3	3
Marc	5	4	5
Shawn	2	3	4

© Education Development Center, Inc.

Name _____ Date _____

Practice
Lesson 3

Breaking Up Numbers to Subtract

Find the difference. Note: some boxes may have a zero.

1

523	=		+	120	+		
−		−		−		−	
162	=		+	60	+		
	=		+		+		

2

445	=		+		+		
−		−		−		−	
228	=		+		+		
	=		+		+		

3

214	=		+		+		
−		−		−		−	
173	=		+		+		
	=		+		+		

4

636	=		+		+		
−		−		−		−	
79	=	0	+		+		
	=		+		+		

Test Prep

5 Sana put 4 beads in each of her 6 pockets. She bought 12 more beads. How many beads does Sana have in all? Explain how you know.

_____

_____

_____

© Education Development Center, Inc.

Name _____ Date _____

Practice
Lesson 4

Comparing Addition and Subtraction

Complete the related addition and subtraction sentences. You may start with any number sentence.

1. $679 - \square = 514$ $\quad$ $514 + \square = 679$ $\quad$ $679 - 514 = \square$ $\quad$ $\square + 514 = 679$

2. $\square + 539 = 991$ $\quad$ $991 - \square = 539$ $\quad$ $539 + \square = 991$ $\quad$ $991 - 539 = \square$

3. $787 + \square = 828$ $\quad$ $828 - 787 = \square$ $\quad$ $828 - \square = 787$ $\quad$ $\square + 787 = 828$

© Education Development Center, Inc.

Test Prep

4.

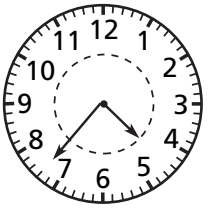

Jared started his homework at the time shown on the clock. He worked for 47 minutes. What time did Jared stop working?

A. 5:07 $\quad$ **C.** 5:22

B. 5:14 $\quad$ **D.** 5:24

Name _____ Date _____

Practice
Lesson 5

Addition Shortcuts and Rounding

Find the sum.

1
```
   22
    1
   15
    6
   27
    5
+   2
```

2
```
    3
    2
    9
    5
    1
    6
+   3
```

3
```
    8
   11
    6
   21
   22
    2
+   4
```

4
```
    4
    4
    7
    2
    1
    3
+   5
```

5
```
   17
    7
   13
   25
   12
    1
+   4
```

6
```
   19
   18
   17
   16
   15
   14
   13
   12
+  11
```

7
```
  426
   43
+  74
```

8
```
   88
  136
+ 412
```

Test Prep

9 Nikolas counted 3 triangles, 6 circles, 7 trapezoids, 5 squares, and 4 hexagons. How many figures did he count?

A. 23 **C.** 25

B. 24 **D.** 26

© Education Development Center, Inc.

Name _____ Date _____

Practice
Lesson 6

Addition and Subtraction Situations

Solve.

1. Valerie had 74 blueberries. She gave 28 blueberries to Stevie. Stevie gave 19 blueberries to Nicole. Together, how many blueberries do Valerie and Stevie have now?

_____

2. A farmer delivered 450 pounds of apples to the grocery store stockroom. The grocery store clerk put 260 pounds of apples on the shelves on Tuesday morning and 170 pounds on the shelves on Thursday morning. How many pounds of apples were in the stockroom on Wednesday?

_____

3. This morning, there were 234 red peppers and 218 green peppers at the grocery store. Altogether 339 peppers were sold today. How many peppers were there at the end of the day?

© Education Development Center, Inc.

Test Prep

4. Carmen has 8 quarters and 8 dimes. Anthony has 10 quarters and 5 nickels. Who has more money? Explain how you know.

_____

_____