Name _____ Date _____ **Activity Master 83**

Class Survey

1. What color is your pencil today?

   red **yellow** **brown** **blue** **other**

2. How many people live in your home?

   _____

3. What is your favorite color?

   _____

4. Where would you rather go on a field trip?

   museum **toy factory** **fire station** **historical site** **zoo**

5. What is the first letter in your name?

   _____

6. How do you get to school?

   bus **car** **walk** **train** **bike** **other**

7. Which sport do you like best?

   baseball **soccer** **basketball** **skating** **football**

© Education Development Center, Inc.

Name _____ Date _____ **Activity Master 84**

Bar Graph

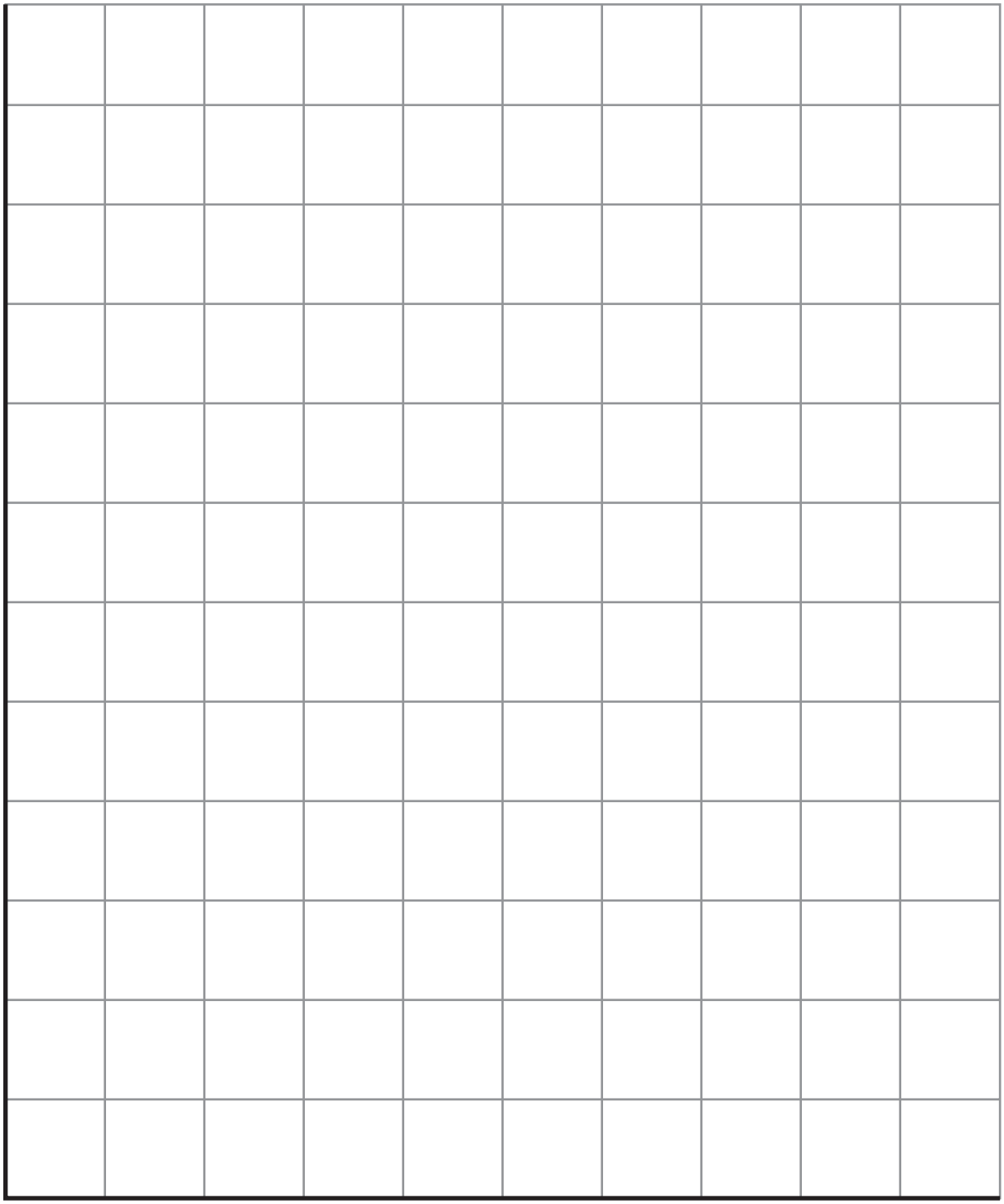

© Education Development Center, Inc.

Name _____ Date _____ **Activity Master 85**

Number Cube Probability Graph

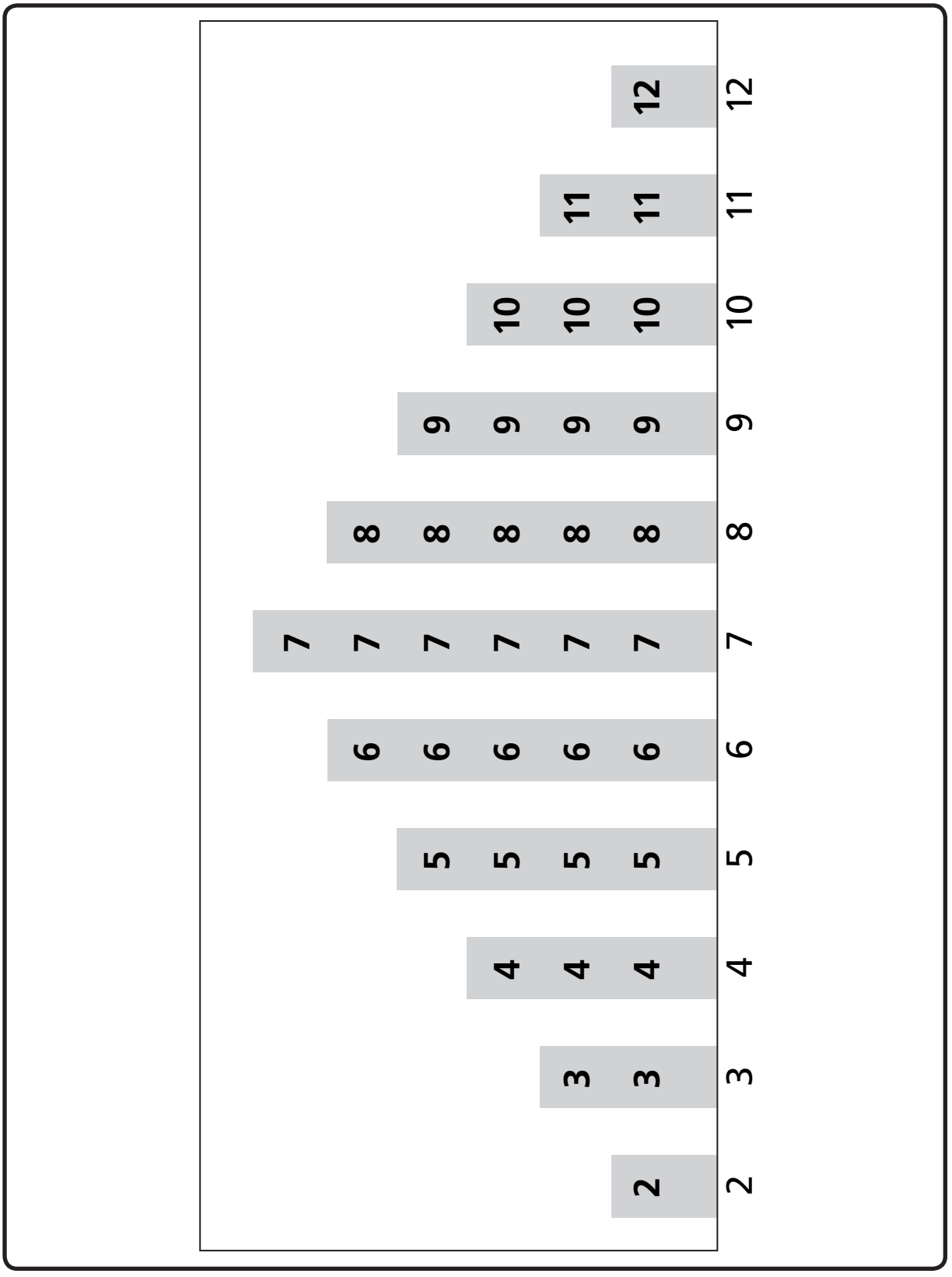

© Education Development Center, Inc.

Name _____ Date _____ **Activity Master 86**

Coin Toss Probability Graph

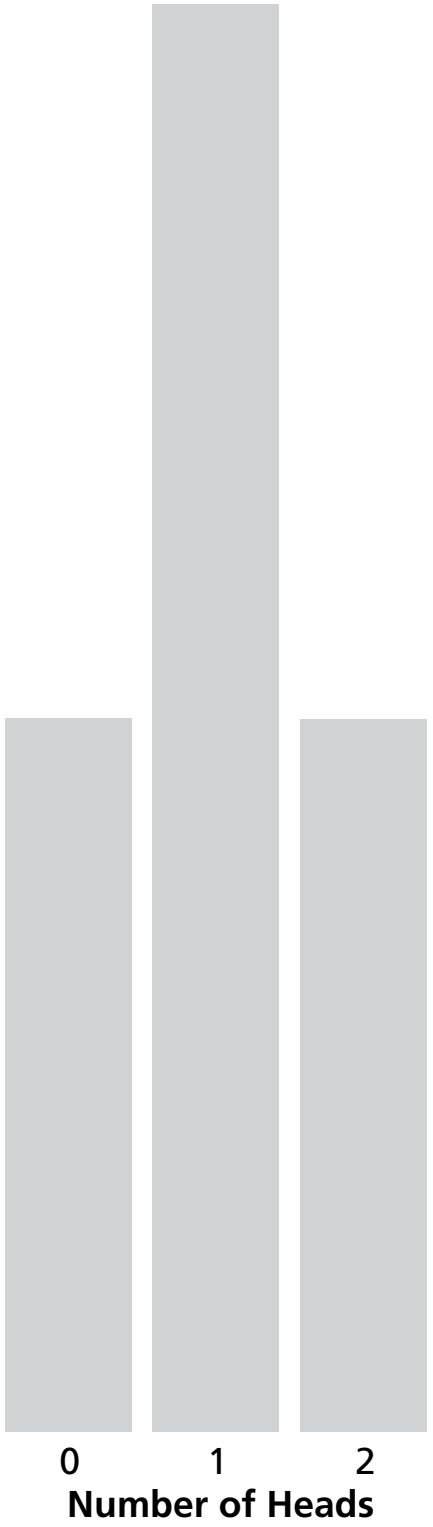

© Education Development Center, Inc.

Name _____ Date _____ **Activity Master 87**

Town Map

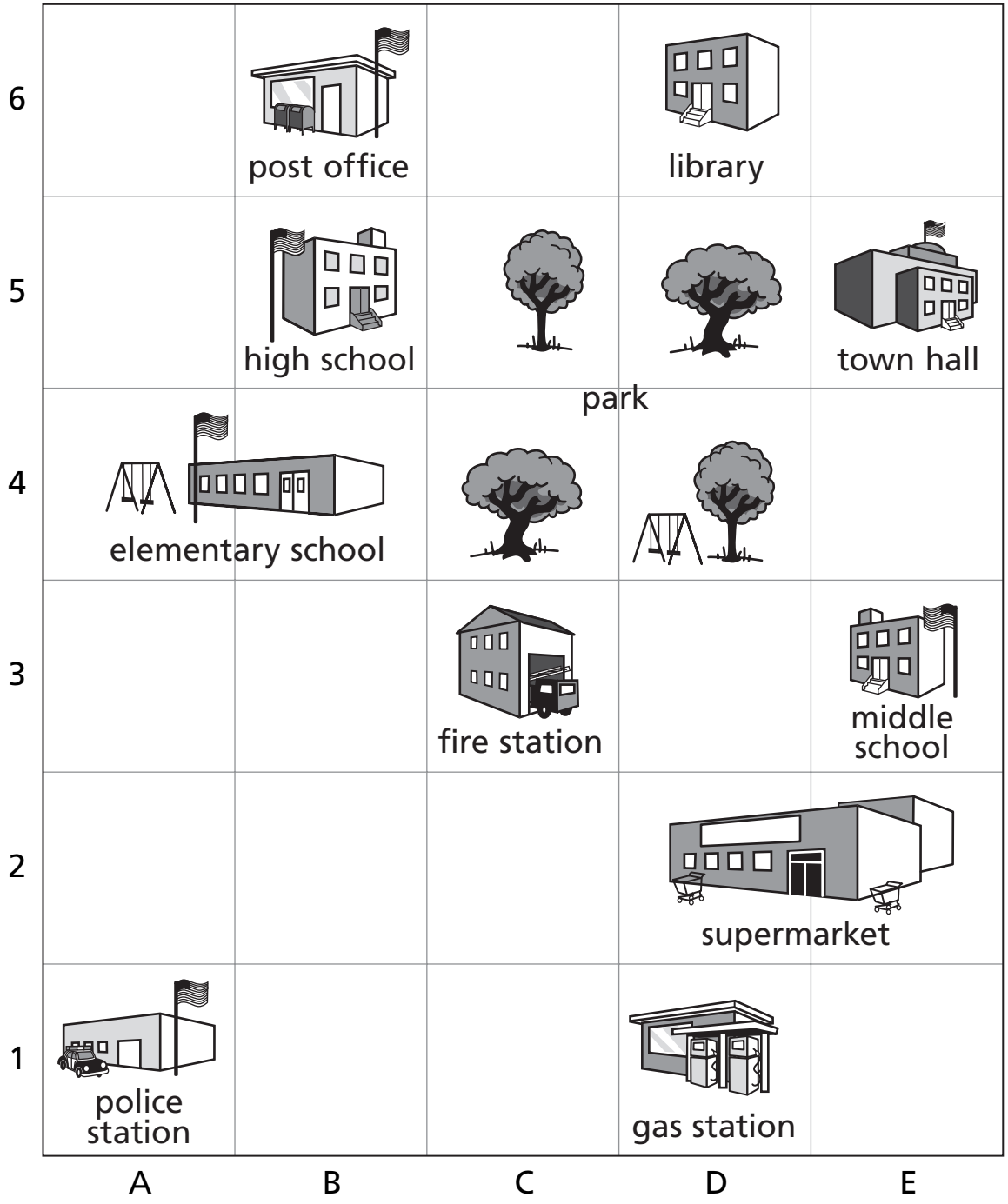

© Education Development Center, Inc.

Name _____ Date _____ **Activity Master 88**

Where's My House?

	A	B	C	D	E
6					
5					
4					
3					
2					
1					

© Education Development Center, Inc.

Name _____ Date _____ **Activity Master 89**

House Pieces

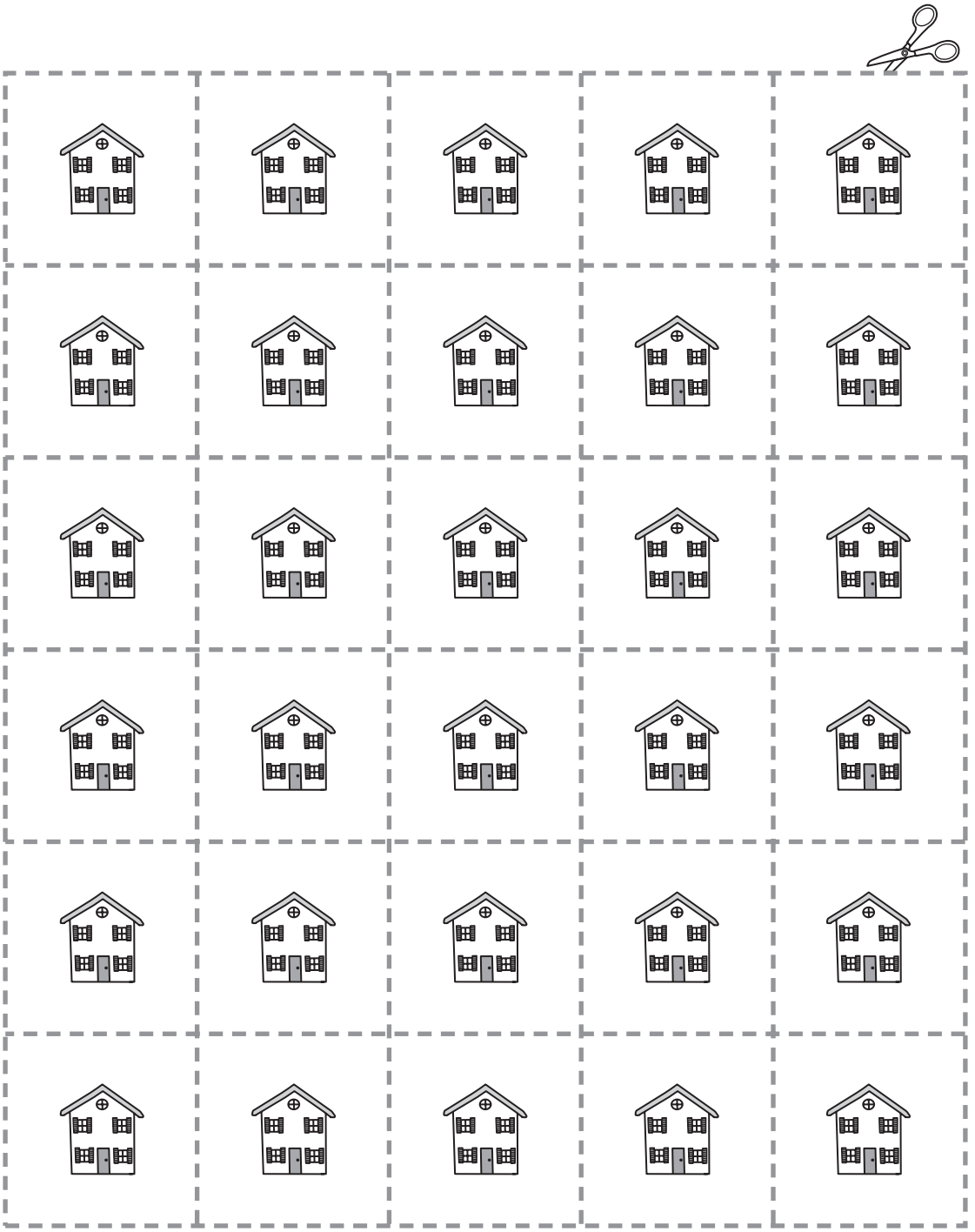

© Education Development Center, Inc.

Name _____ Date _____ **Activity Master 90**

Town Street Map

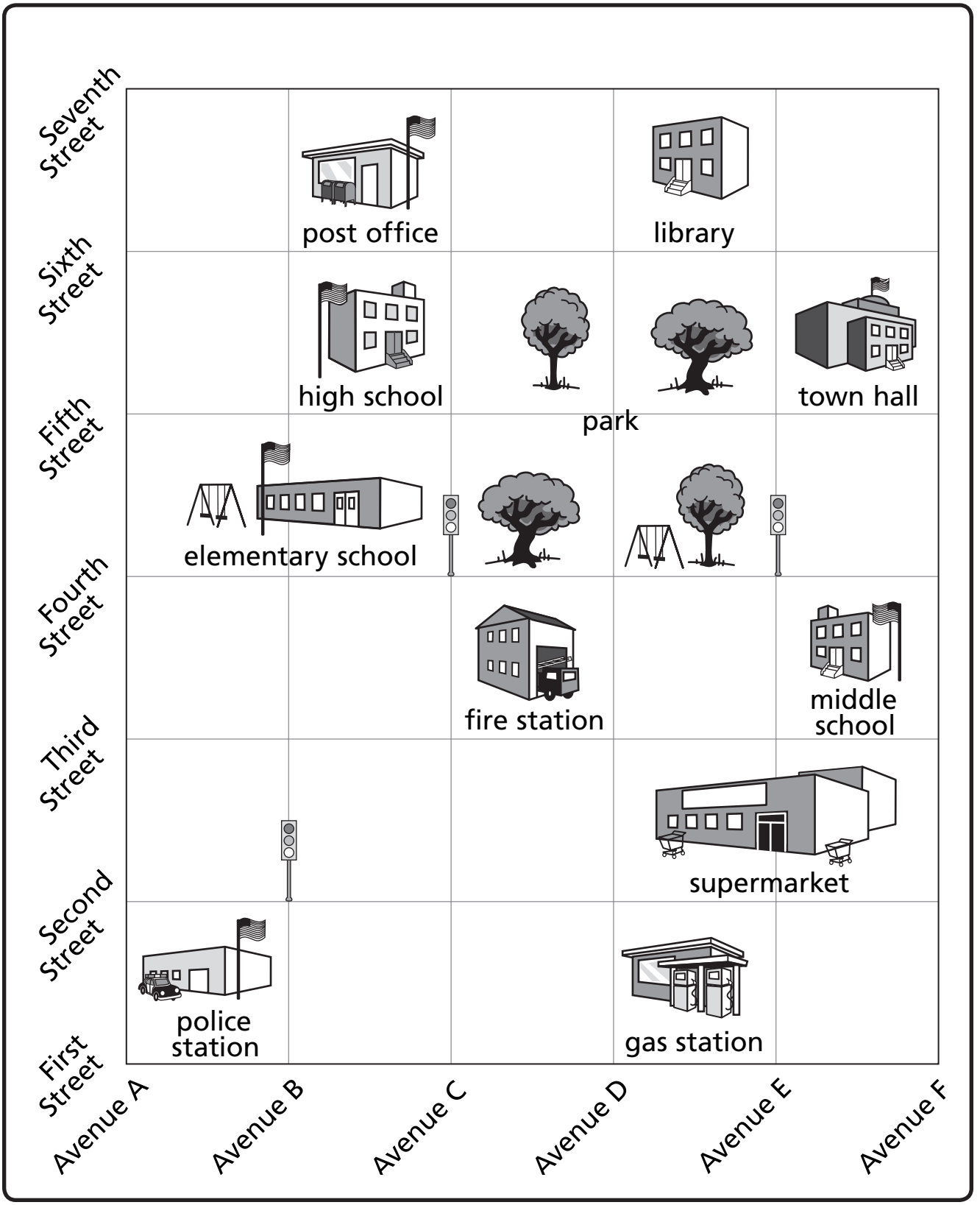

© Education Development Center, Inc.

Name _____ Date _____ **Activity Master 91**

Open Number Sentences

A

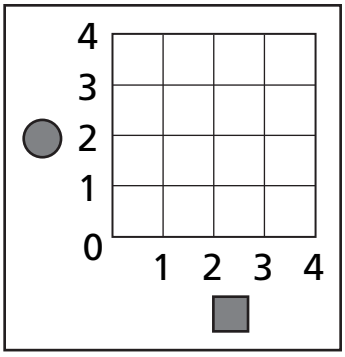

■ + ● = **4**

■						
●						

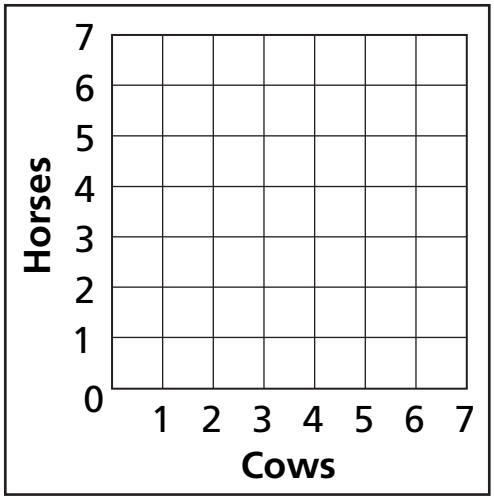

B Farmer Anne says that in her fields, there is always one less horse than there are cows.

$C - 1 = H$

C						
H						

© Education Development Center, Inc.