Name _____ Date _____

Extension
Lesson 1

Introducing Area

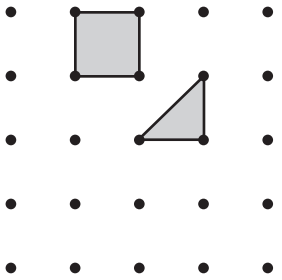

The square on the geoboard below has an area of 1 square unit. The triangle has an area of $\frac{1}{2}$ square unit.

Draw squares or triangles that have the given areas.

1
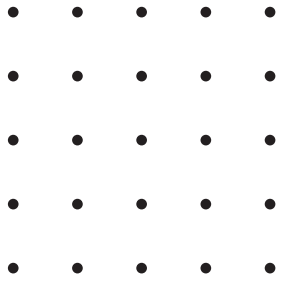
2 square units

2
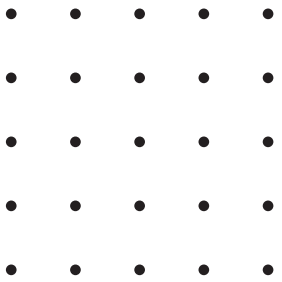
3 square units

3
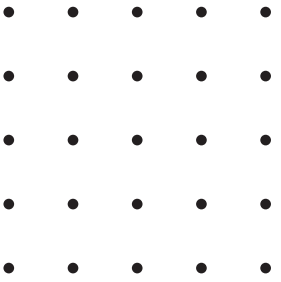
4 square units

4
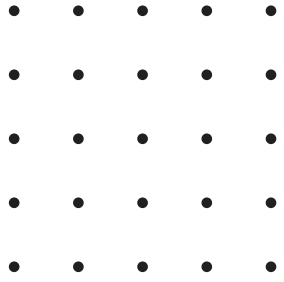
5 square units

5
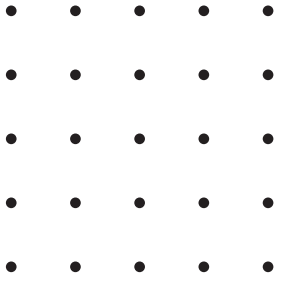
6 square units

6
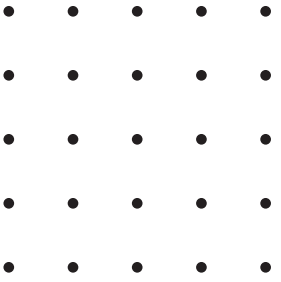
7 square units

7
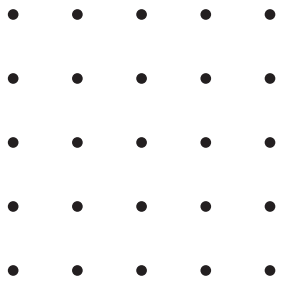
8 square units

8
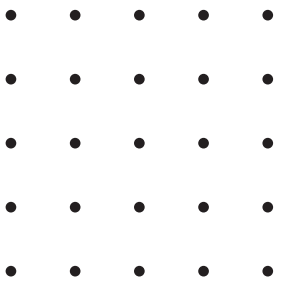
9 square units

9
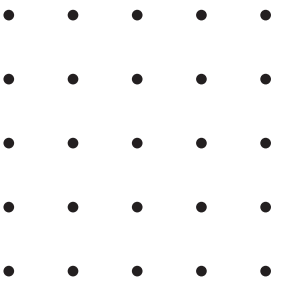
12 square units

© Education Development Center, Inc.

Name _____ Date _____

Extension
Lesson 2

Assembling Congruent Figures to Find Area

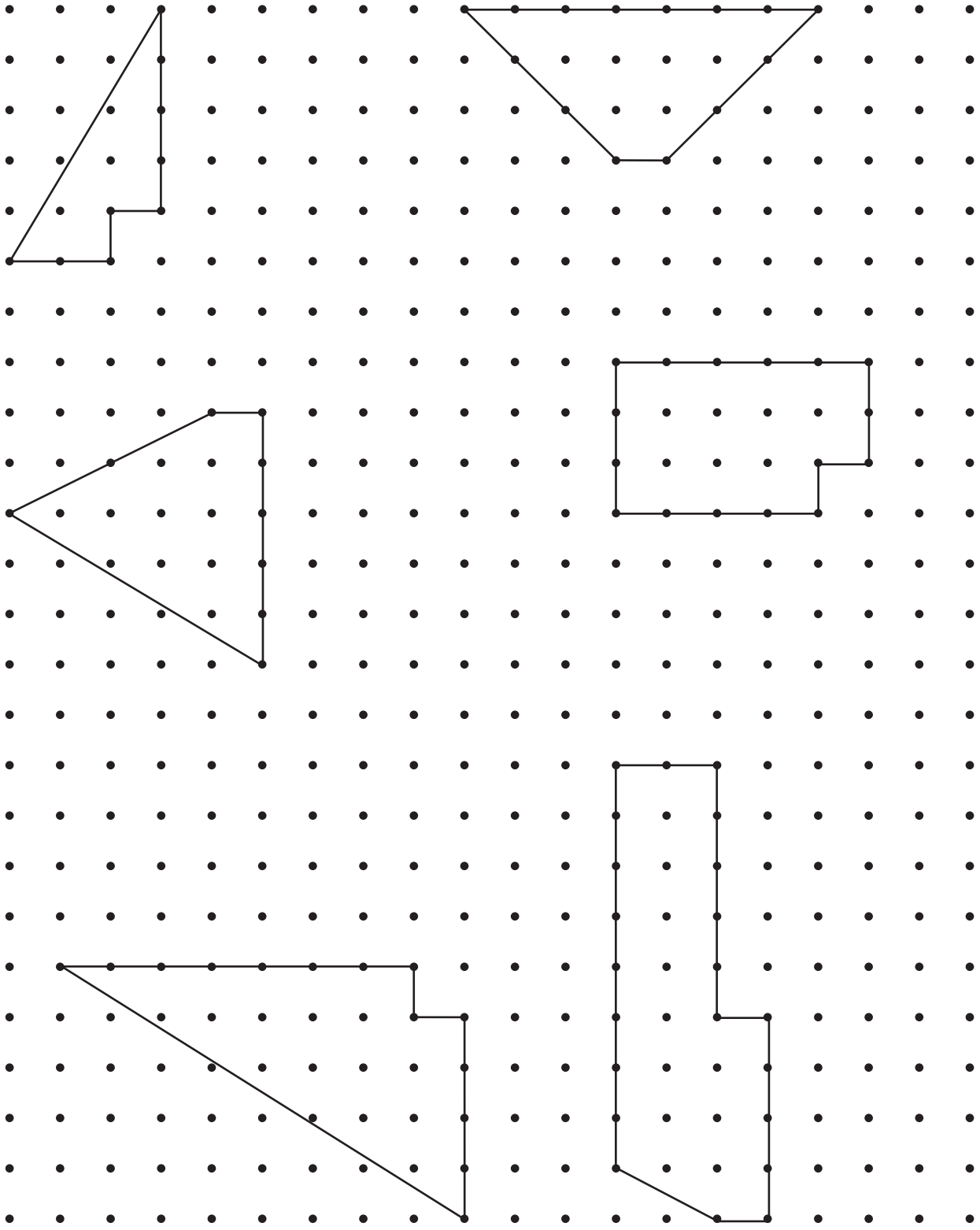

Draw a reflection to make congruent figures.

© Education Development Center, Inc.

Name _____ Date _____

Extension
Lesson 3

Using Known Areas to Find Unknown Areas

Find the area of each figure. Use the dashed lines to help you. The smallest square on the grid has an area of 1 square unit.

1

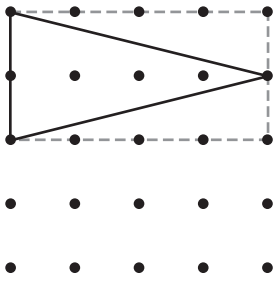

_____ square units

2

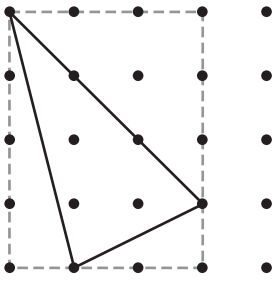

_____ square units

3

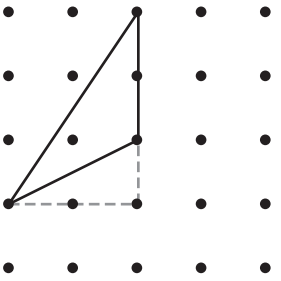

_____ square units

4

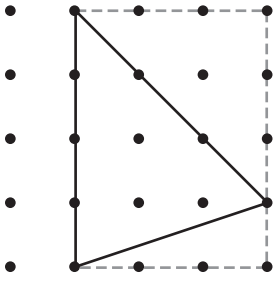

_____ square units

5

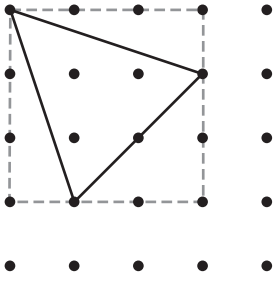

_____ square units

6

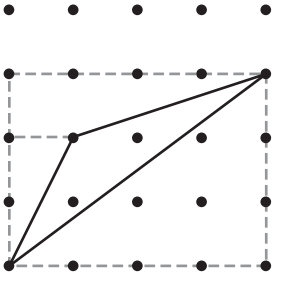

_____ square units

7

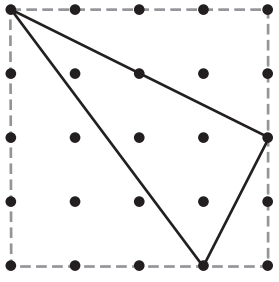

_____ square units

8

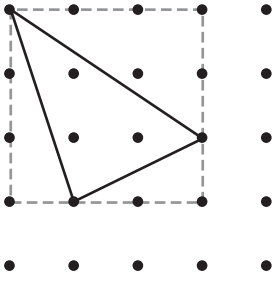

_____ square units

9

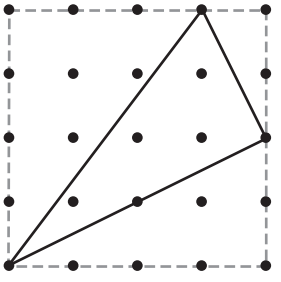

_____ square units

© Education Development Center, Inc.

Name _____ Date _____

Extension
Lesson 4

Introducing Standard Units for Measuring Area

Find each area in the units named.

1

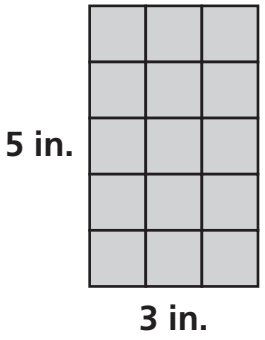

Area = _____ square inches

2

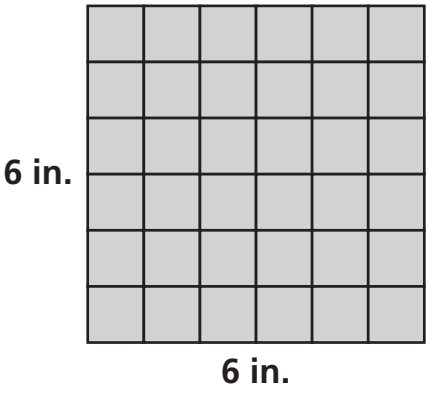

Area = _____ square inches

3

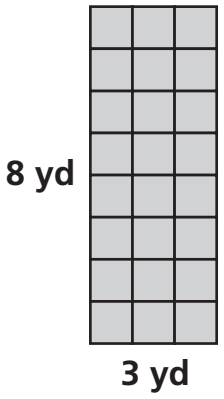

Area = _____ square feet

4

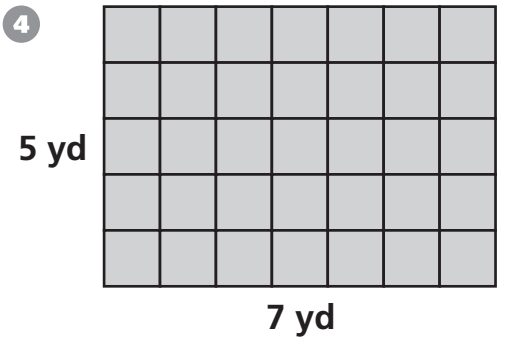

Area = _____ square feet

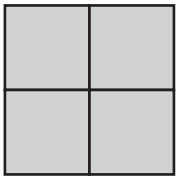

5 Each square is 1 ft by 1 ft.

Area = _____ square inches

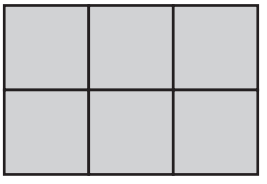

6 Each square is 12 ft by 12 ft.

Area = _____ square feet

© Education Development Center, Inc.

Name _____ Date _____

Extension
Lesson 5

Estimating Area in Standard Units

Estimate the area of each figure.

1

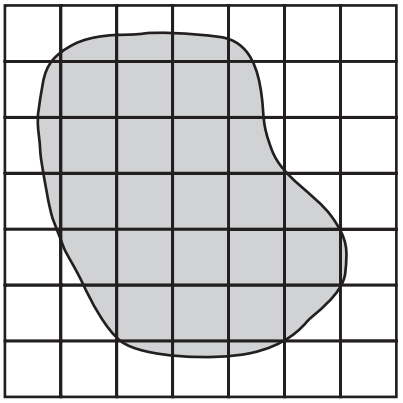

Area is about _____ square units.

2

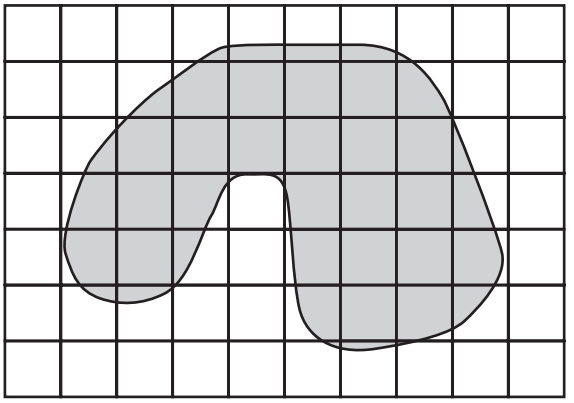

Area is about _____ square units.

3

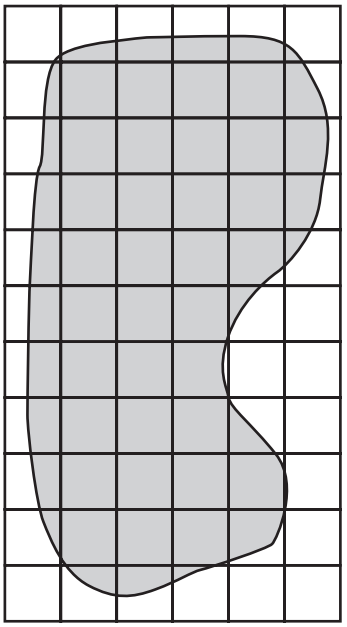

Area is about _____ square units.

4

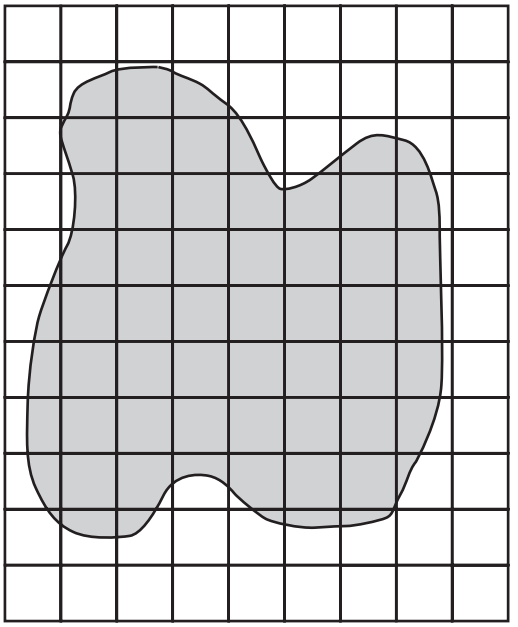

Area is about _____ square units.

© Education Development Center, Inc.

Name _____ Date _____

Extension
Lesson 6

Introducing Perimeter

For each figure, draw another figure that meets the given condition.

1

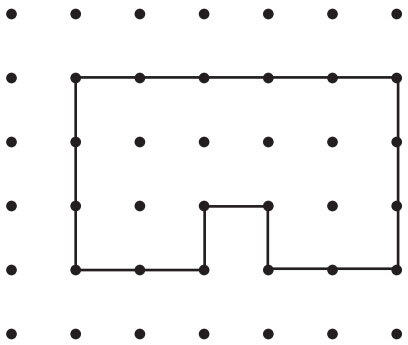

Draw a figure that has a larger area but a smaller perimeter.

2

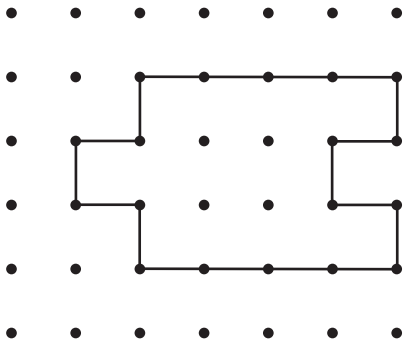

Draw a figure that has the same perimeter but a smaller area.

3

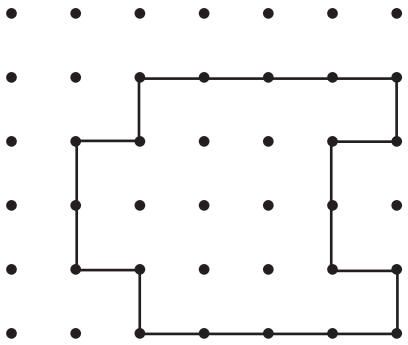

Draw a figure that has the same perimeter but a larger area.

4

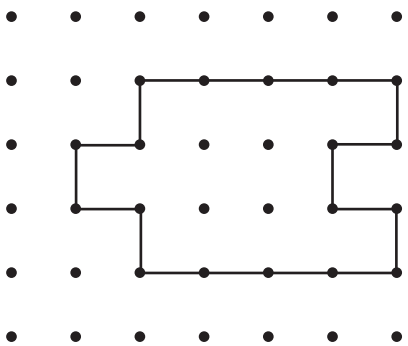

Draw a figure that has the same area but a larger perimeter.

© Education Development Center, Inc.

Name _____ Date _____

Extension
Lesson 7

Connecting Perimeter and Area

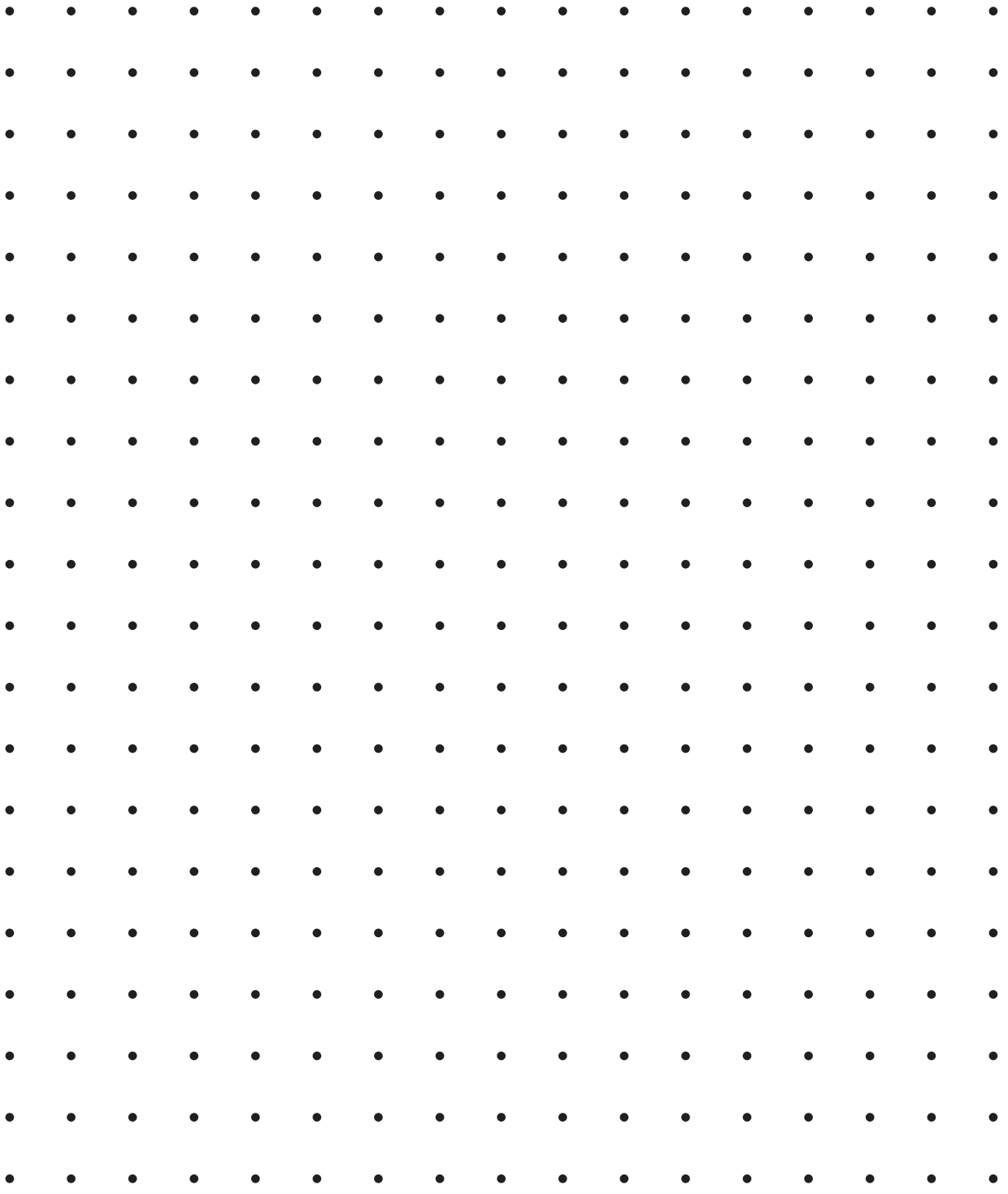

Draw as many rectangles as you can on the grid whose perimeter is 24 centimeters. The length of each side should be a whole number of centimeters. Each unit in the grid measures 1 square centimeter. Write the area inside each rectangle.

© Education Development Center, Inc.